Monday 2nd February 2026

Our Maths Learning Journey

Key vocabulary:

tens and ones
place value
compare
greater than
less than
multiples
height / length
short, shorter, shortest, long, longer, longest,
tall, taller, tallest, non-standard unit,
standard unit, centimetres

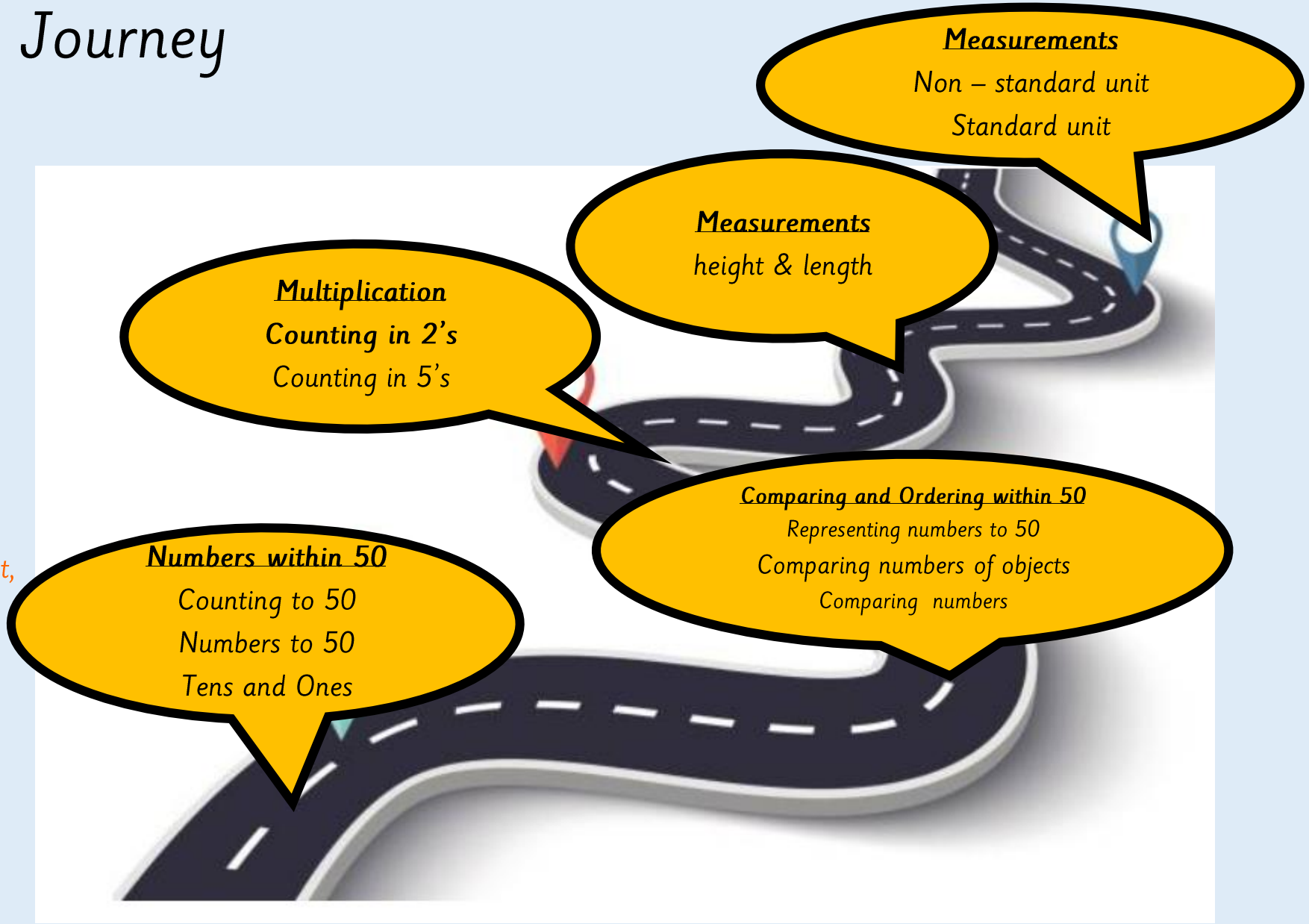

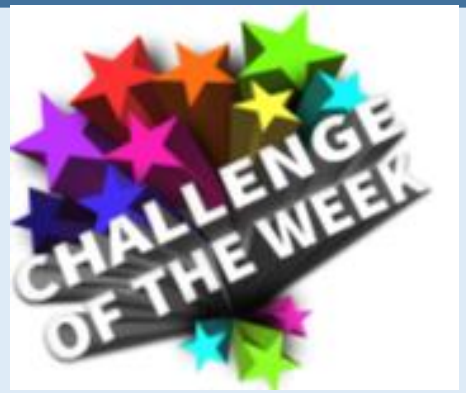

2

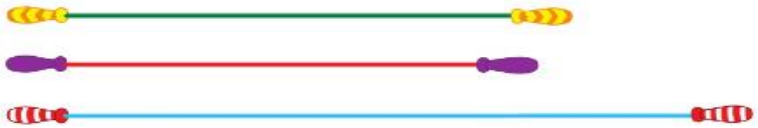

Complete the sentences.

longest
longer
shortest
shorter

The second _____ is _____ than the first _____.

The third _____ is the _____ _____.

3 How can you compare lengths and heights in your group?

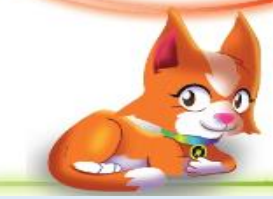

CHALLENGE

How many ways can you order yourselves?

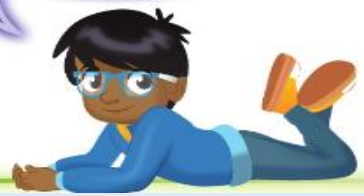

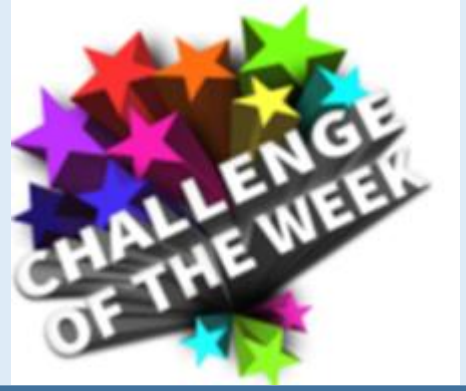

Do we all have to be standing up or sitting down to compare us?

LQ: Can I measure using non standard units?

02.02.26

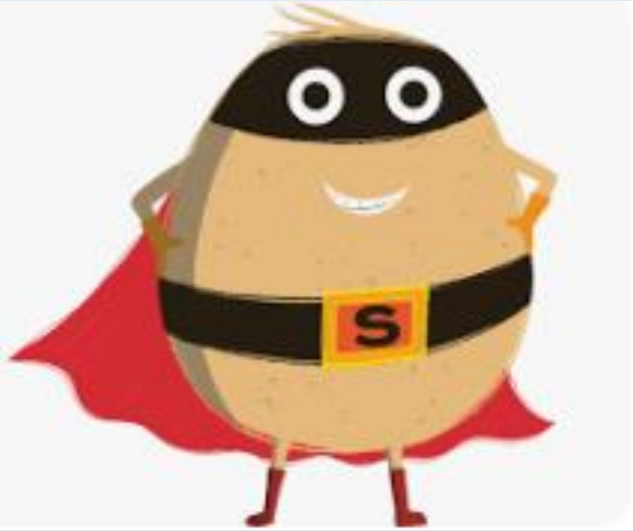

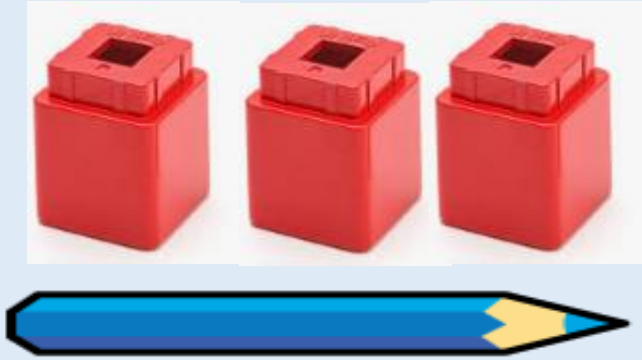

Supertato says that the pencil is 3 cubes long.

TPs- Is he correct or incorrect?

How do you know?

02.02.26

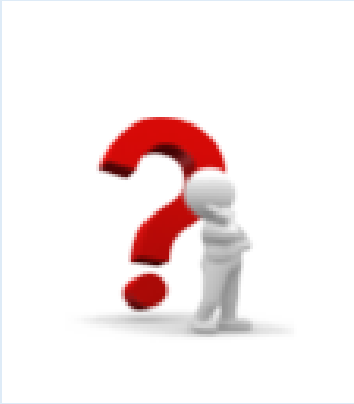

LQ: Can I measure using non – standard units?

Steps to success

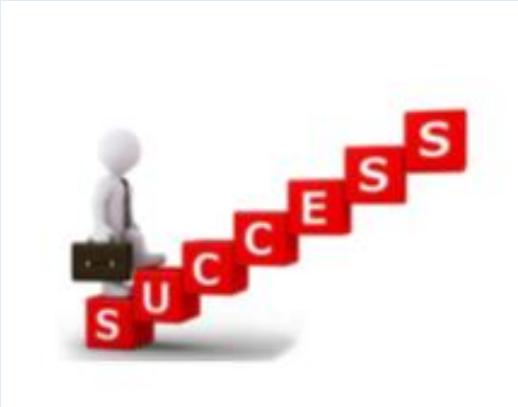

- I understand measurement.
- I can measure the height and length of an object.
- I can use non standard units to measure the length and height of an object.

Star words

measurement

Length

measurement

Height

non- standard units

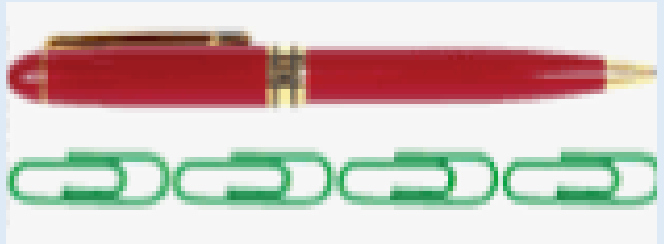

LQ: Can I measure using non standard units?

02.02.26

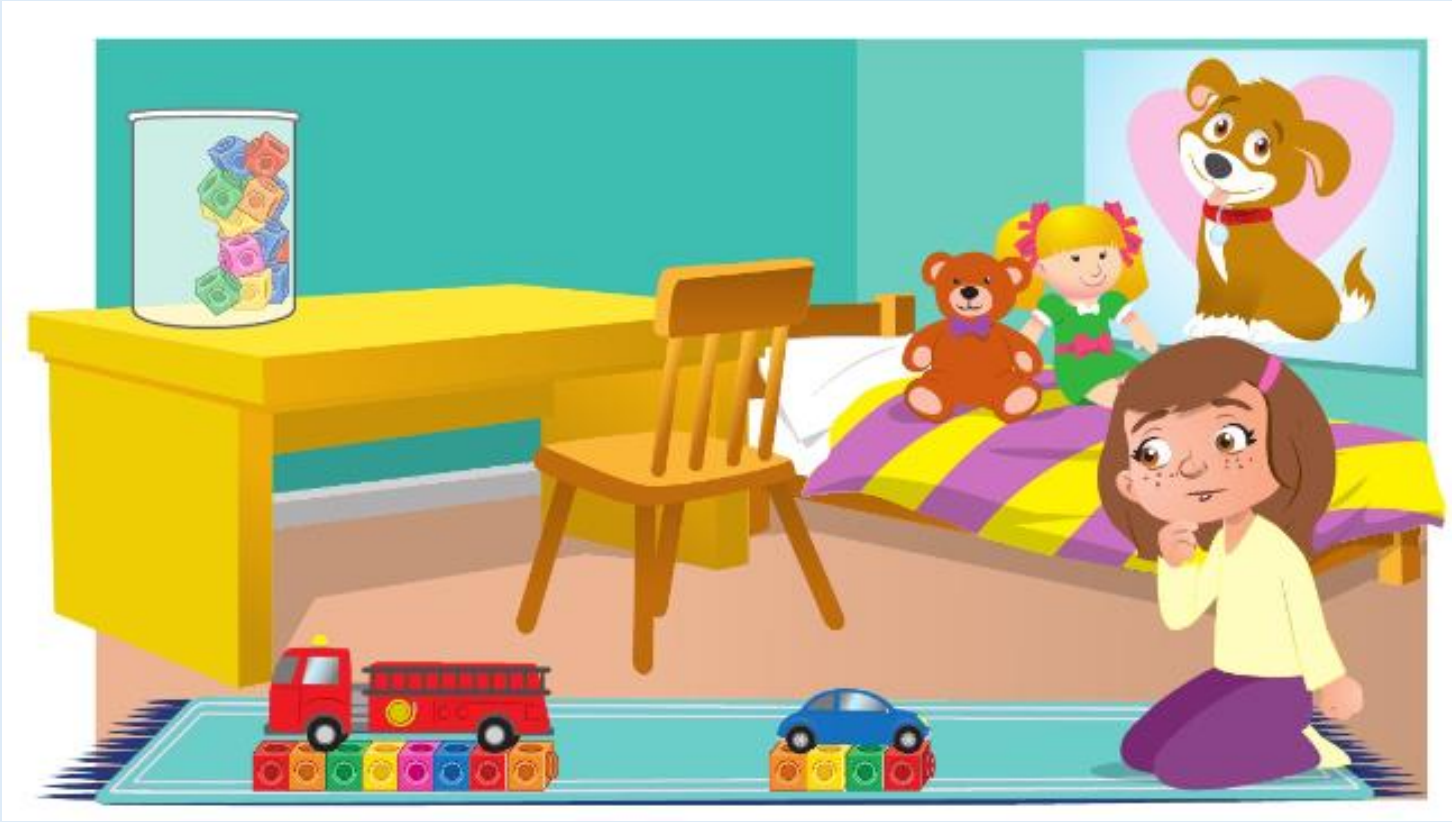

TPs: Which is longer, the car or the fire engine?

The ____ is longer because...

TPs: How many cubes long are the car and the fire engine?

The car is ____ cubes long and the fire engine is ____ cubes long.

LQ: Can I measure using non standard units?

02.02.26

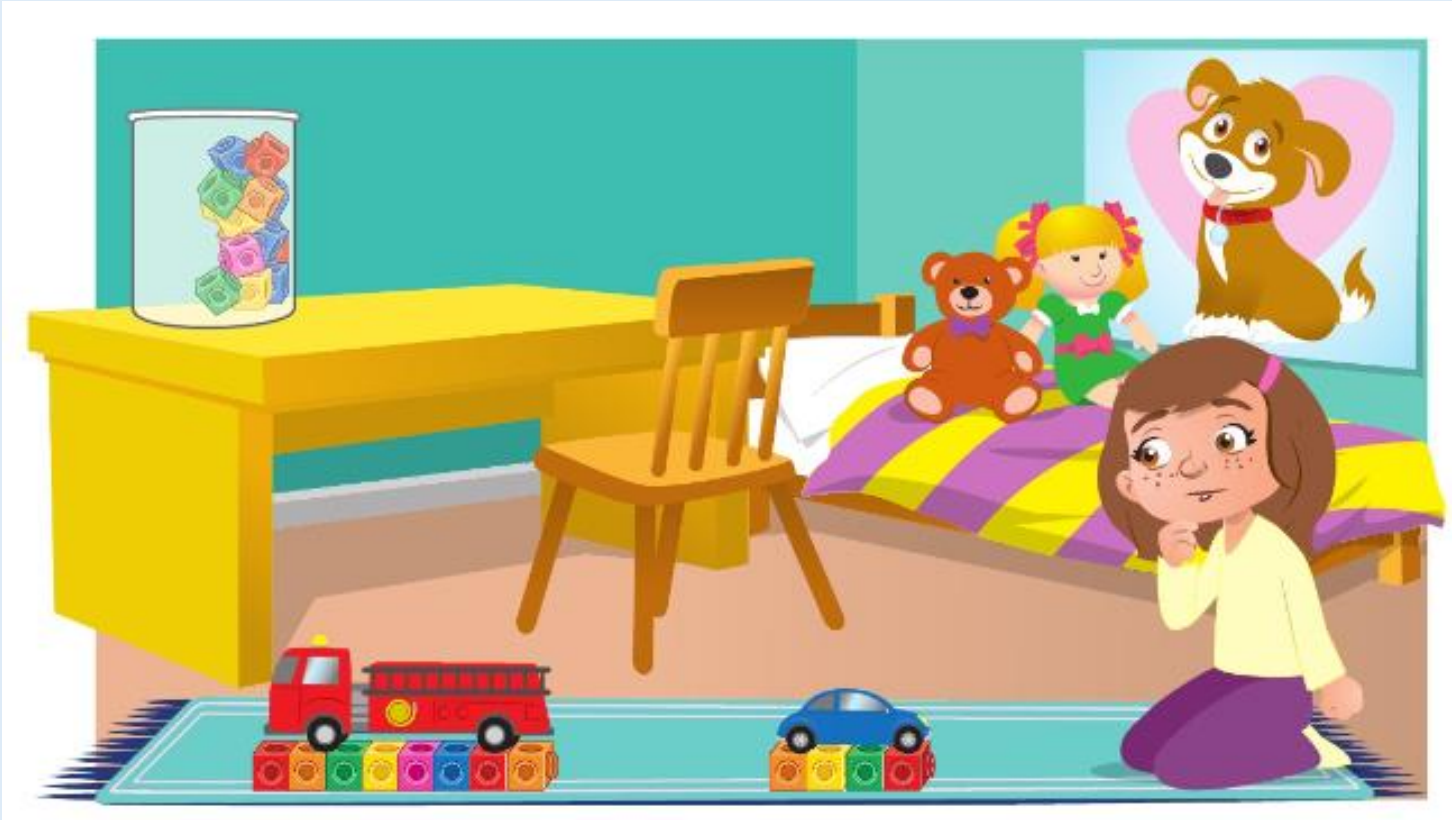

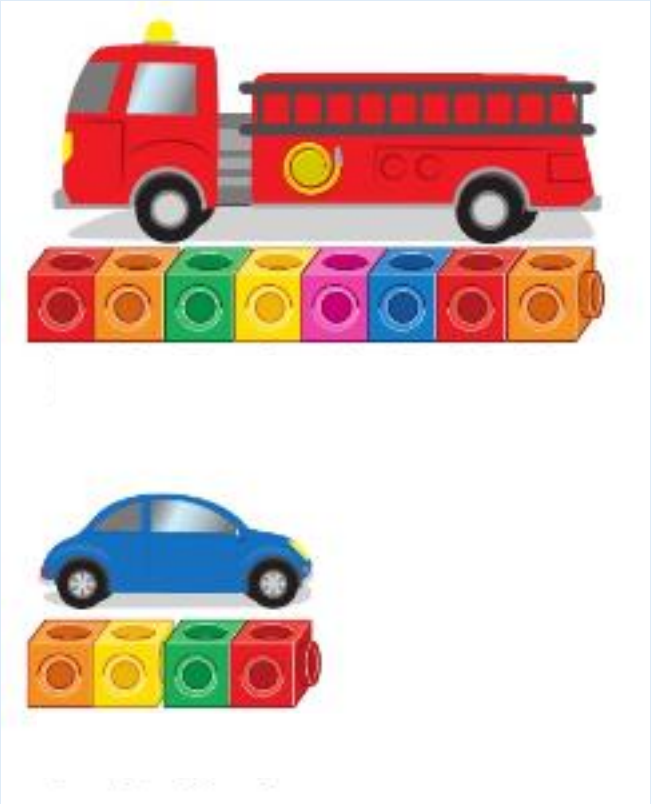

TPs: How many cubes long are the car and the fire engine?

The car is ____ cubes long and the fire engine is ____ cubes long.

02.02.26

LQ: Can I measure using non standard units?

Complete the statements.

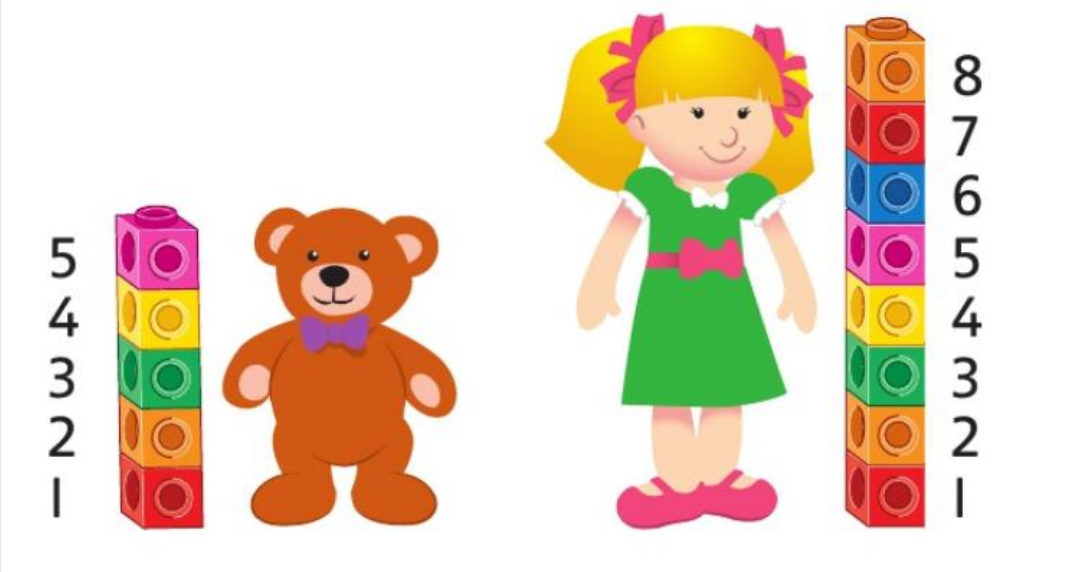

The doll is _____ cubes tall.

The teddy bear is _____ cubes tall.

The teddy bear is _____ than the doll.

Self assessment

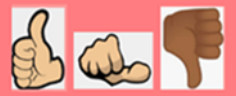

Do you understand how to measure using non-standard unit?

02.02.26

LQ: Can I measure using non standard units?

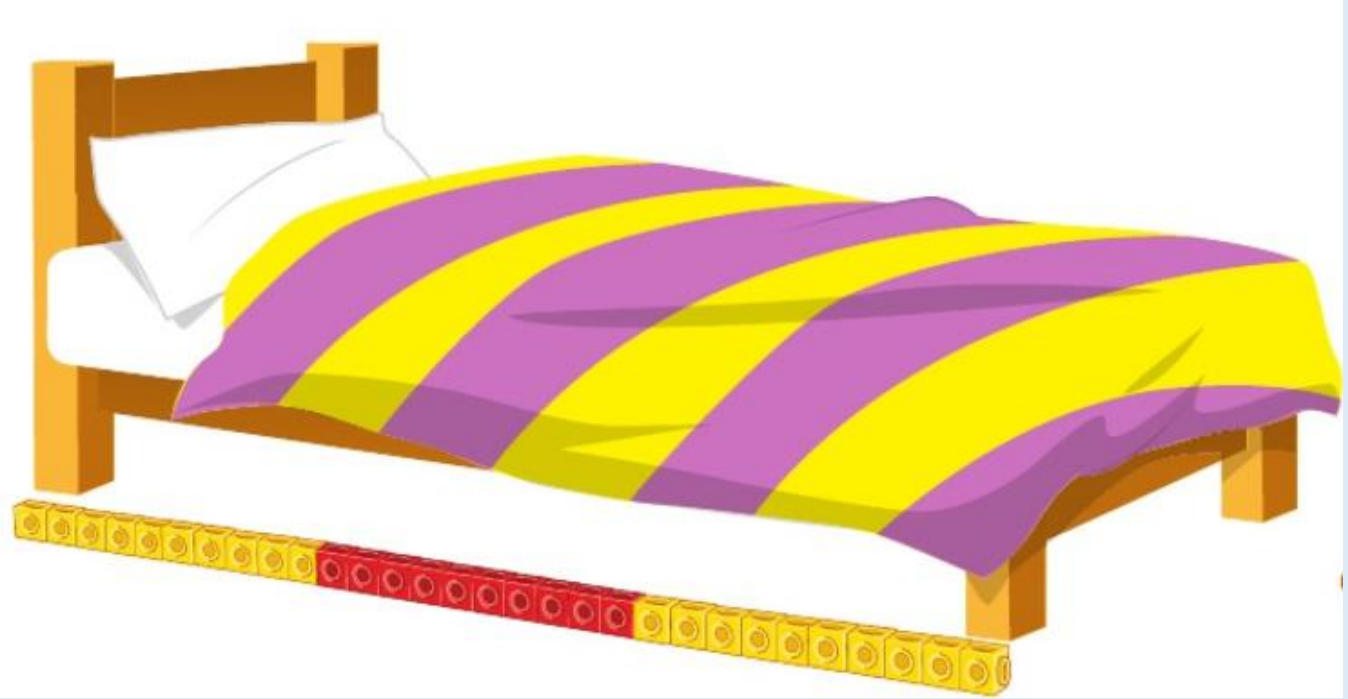

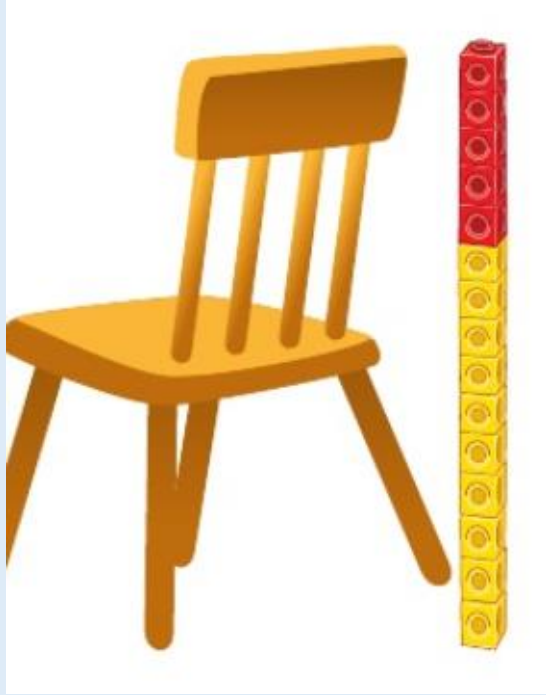

Complete the statements.

The bed is _____ cubes long.

The chair is _____ cubes tall.

LQ: Can I measure using non standard units?

Task

02.02.26

1.	2.	3.
Comeplete the statements.	Mo is measuring the length of the ribbon. 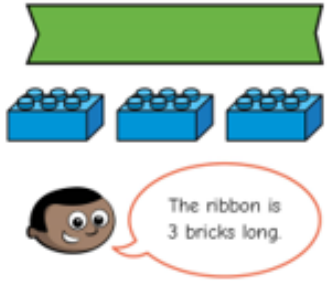 What mistake did Mo make? Sentence starter His mistake is…	Tick the correct sentences. 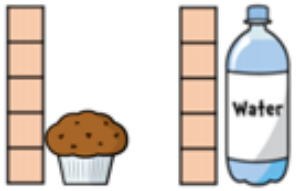 The muffin is 5 squares tall. The water bottle is 5 squares tall. The muffin is 3 squares shorter than the water bottle.

1.

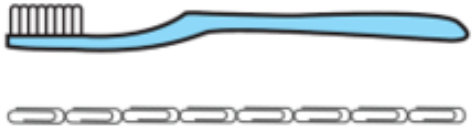

The tooth brush is _____ paper clips long.

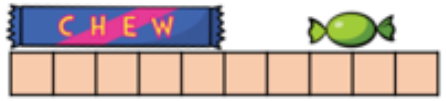

The chew is _____ squares long.

The sweet is _____ squares long.

The chew is _____ squares longer than the sweet.

Object	Number of cubes
scissors 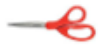	_____ cubes long.
water bottle 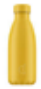	_____ cubes tall.
pencil pot 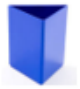	_____ cubes tall.
picture book 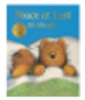	_____ cubes long.

Self assessment

Do you understand the tasks?

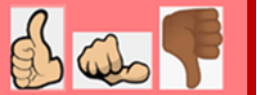

Tuesday 3rd February 2026

LQ: Can I solve a worded maths problem?

03.02.26

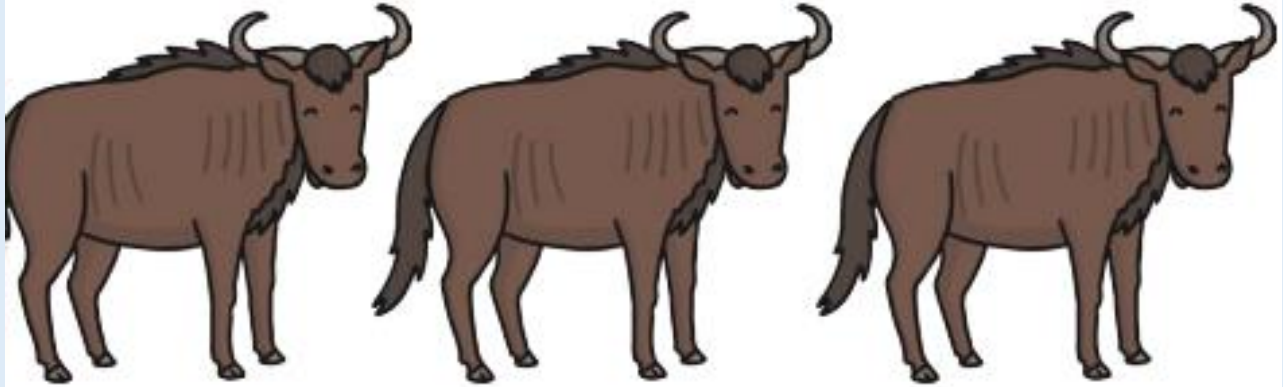

20 wildebeest are grazing. 12 get scared and run away.

How many wildebeest are left?

TPs- Do we add or subtract to solve the problem?

03.02.26

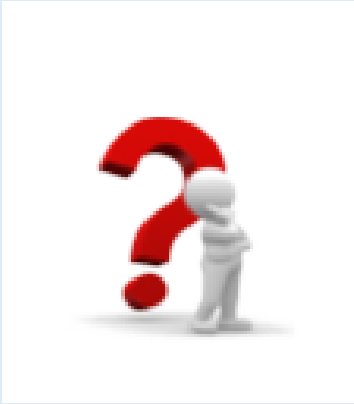

LQ: Can I measure using a standard unit?

Steps to success

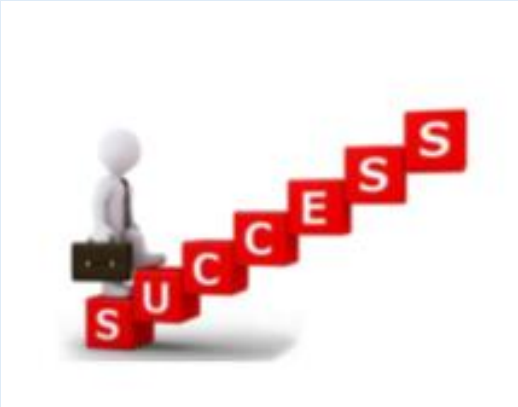

- I understand measurement.
- I understand what a standard unit is.
- I can measure using a standard unit.

Star words

measurement

Length

measurement

Height

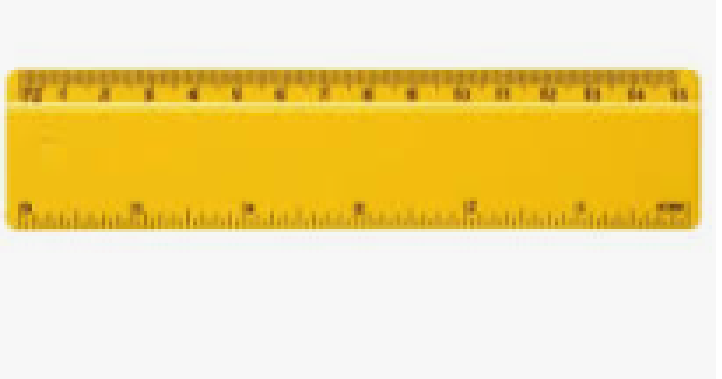

standard unit / ruler

LQ: Can I measure using a standard unit?

03.02.26

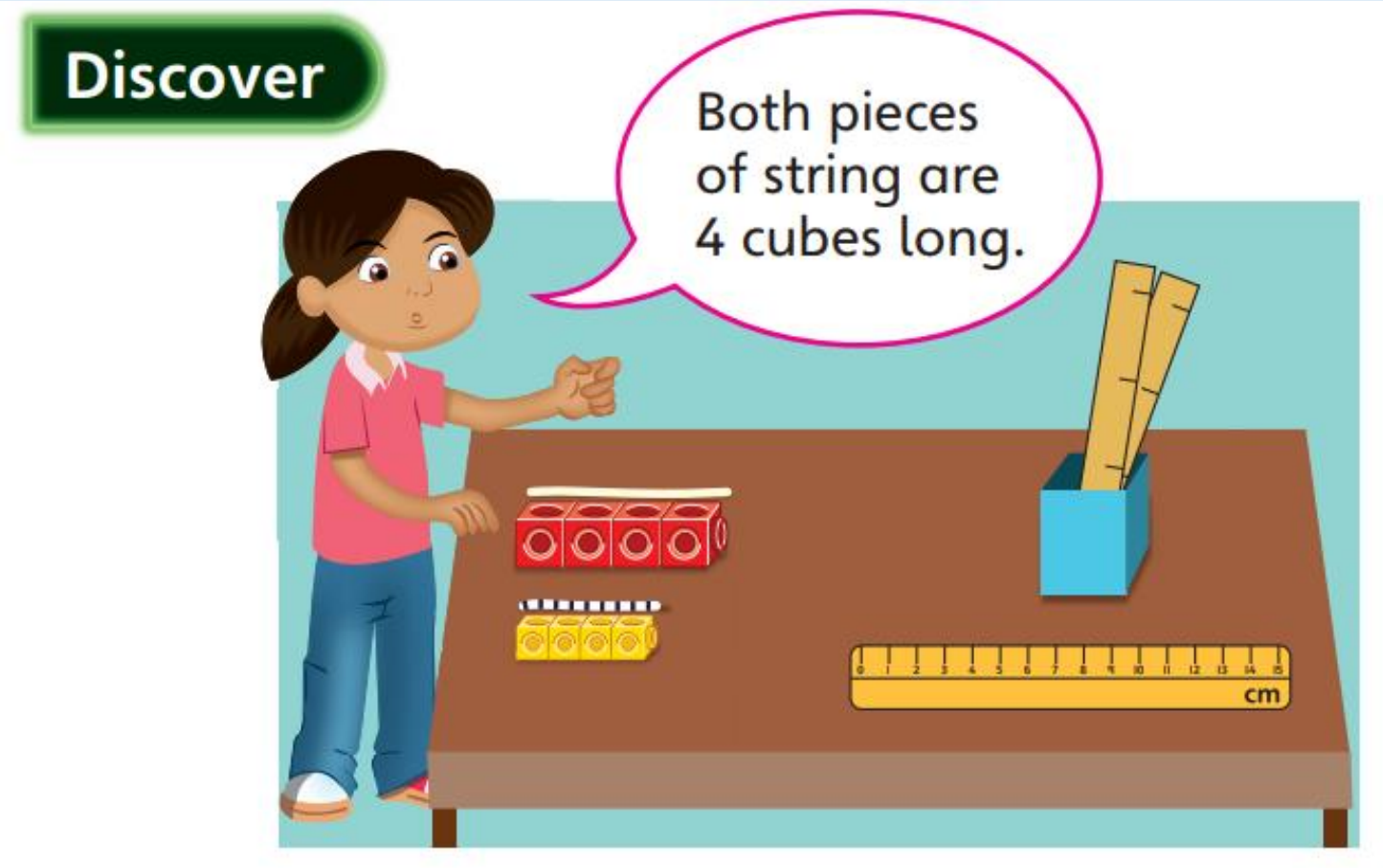

TPs: Which is the longer piece of string?

Explain how both pieces of string can be 4 cubes long.

LQ: Can I measure using a standard unit?

03.02.26

Measurement

You can **measure** using **non- standard units** such as cubes, paper clips, feet. Although non standard do not always tell you the exact **measurement** of an object.

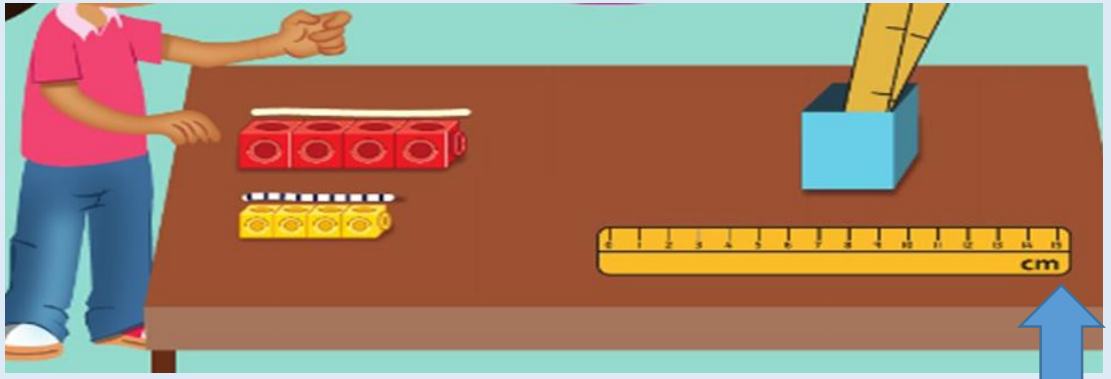

Both pieces of string had the same amount of cubes but are **different lengths because the cubes are different sizes**.

This is when you need a **standard unit** like a **ruler**. A ruler will give you the **exact measurement** of the string.

LQ: Can I measure using a standard unit?

03.02.26

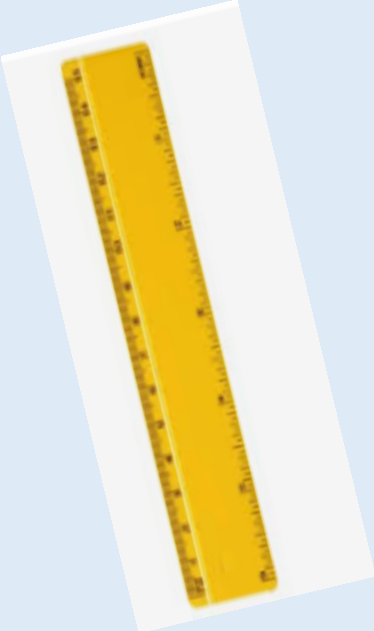

The **standard units** on a **ruler** is **centimetres (cm)** , millimetres (mm) or inches (inch) .

Today we will focus on **centimetres**.

That is the **metric unit**.

03.02.26

LQ: Can I measure using a standard unit?

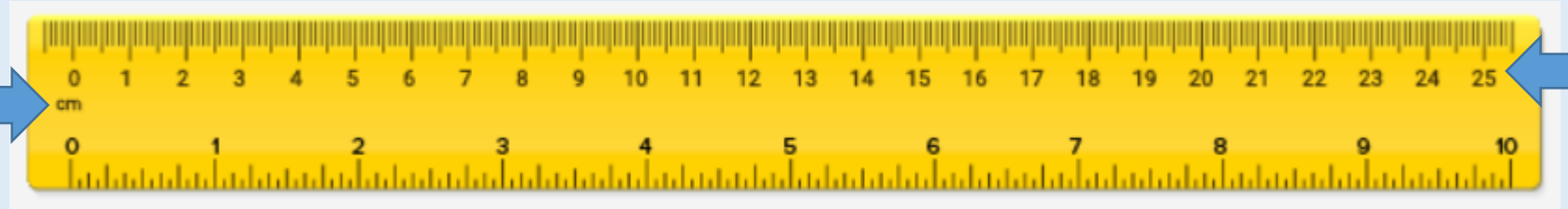

CM means centimetres.

These numbers tell you measurement in centimetres.

LQ: Can I measure using a standard unit?

When **measuring** using a **ruler** you still need to remember the **baseline point** to **measure** fairly. This ruler starts from 0cm but some rulers start from 1cm.

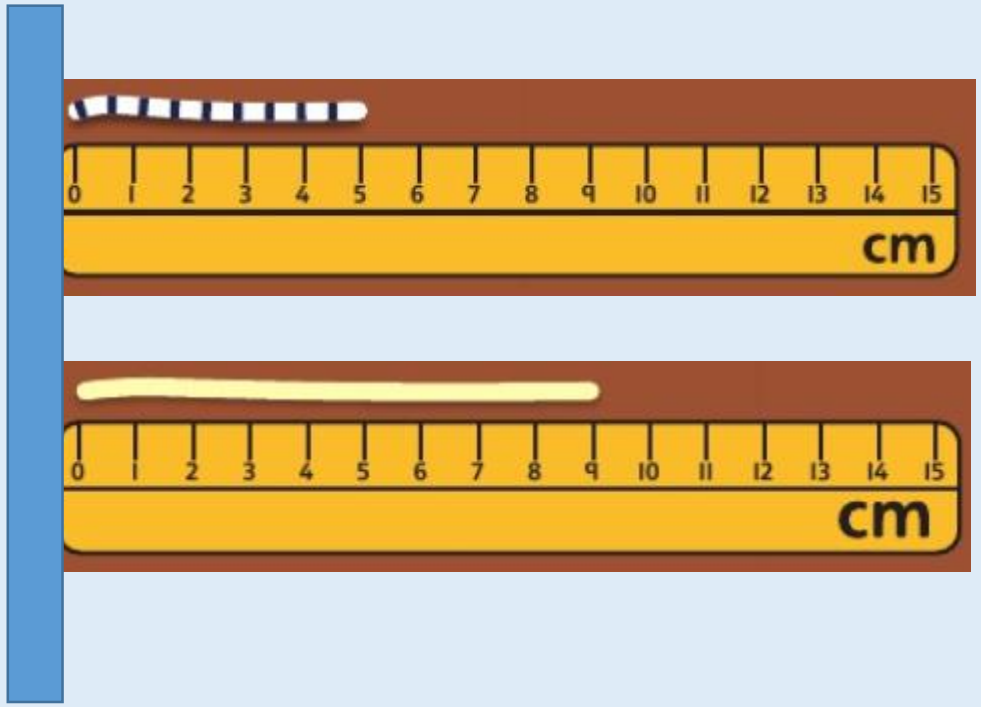

You can use a **ruler** to **measure** the **length** or the **height** of an object.

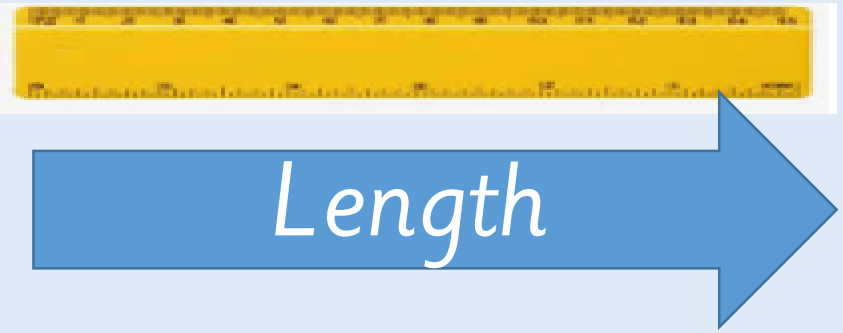

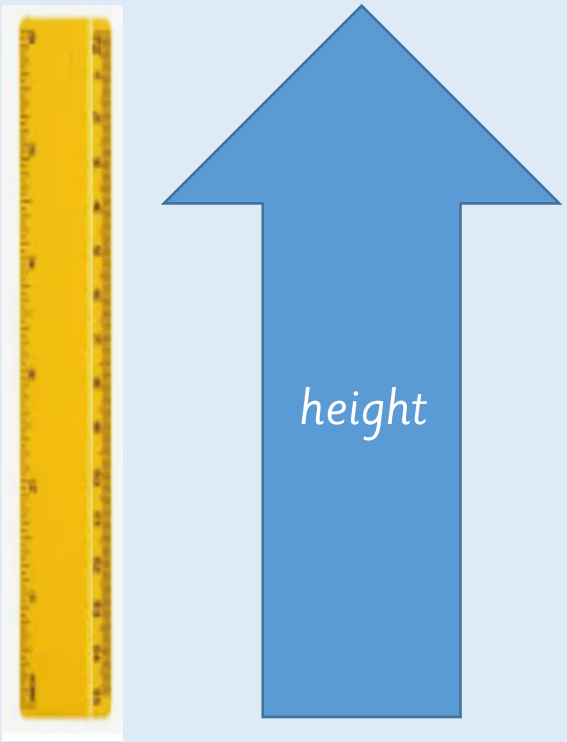

Let's **measure** the **length** of both pieces of string using a **ruler**.

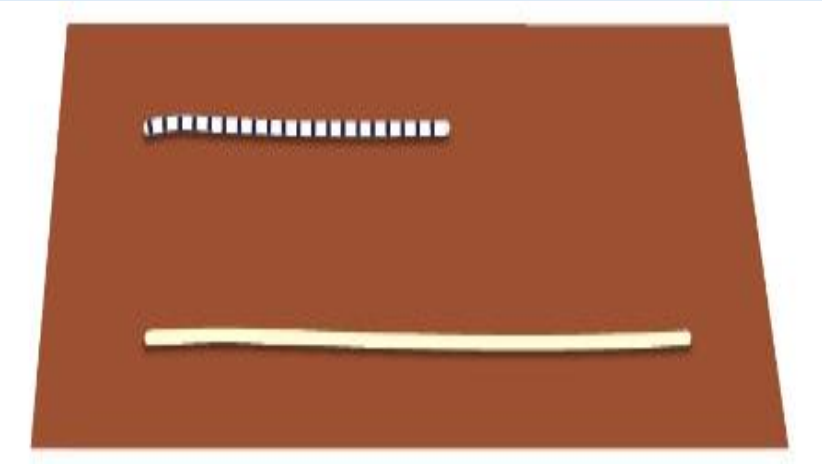

Teacher to model measuring two different size string and the recording of measurement using cm.

Self assessment

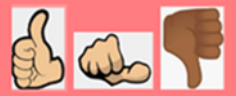

Do you understand how to measure using the standard unit CM?

LQ: Can I measure using a standard unit?

03.02.26

Let's **measure** the **height** of my pencil pot, using a **ruler**.

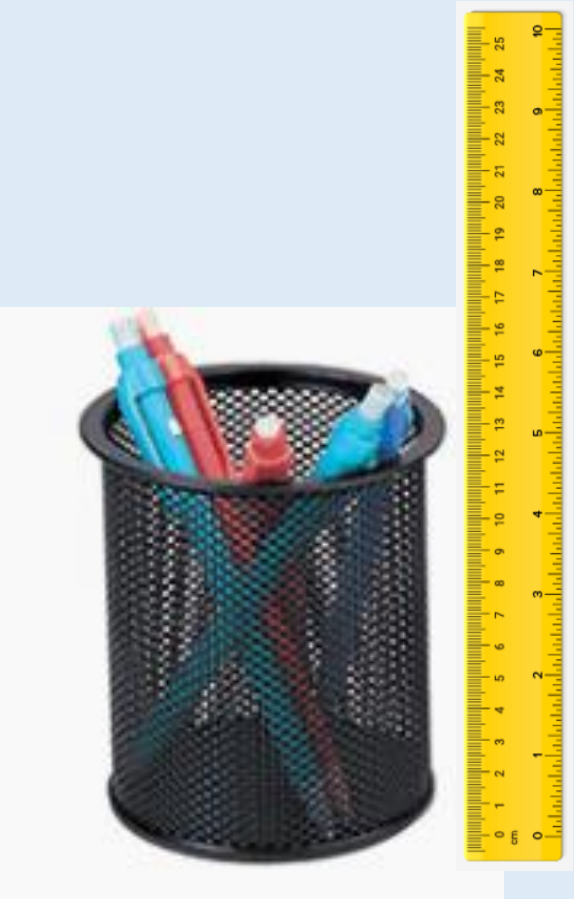

Teacher to model the recording of measurement using cm.

LQ: Can I measure using a standard unit?

03.02.26

Task

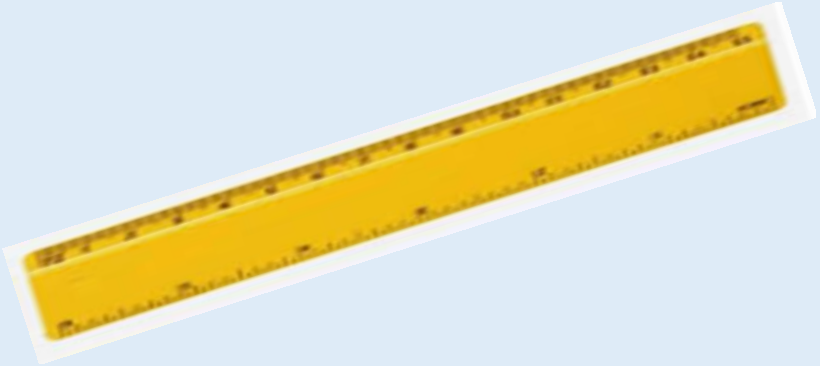

Practical activity!

Using a **ruler, measure** the **length** or **height** of an object and record the measurement on your whiteboard. Remember to add **cm- centimetres**.

Self assessment

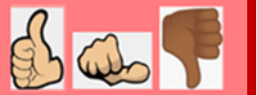

Do you understand the task?

Wednesday 4th February 2026

L.Q. Can I solve a worded maths problem?

04.02.26

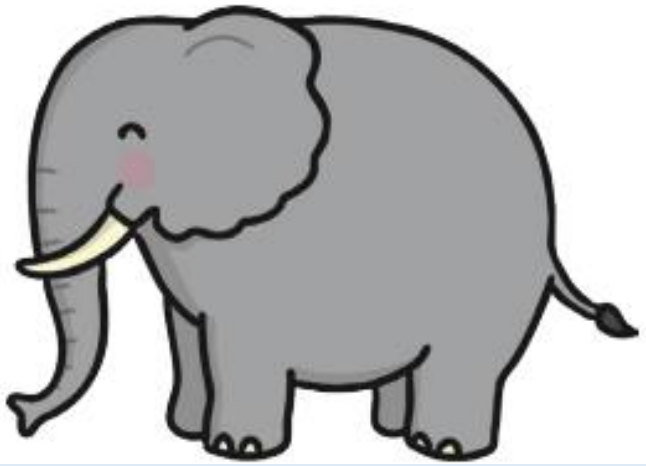

A herd of 11 elephants joins up with another herd of 5.

How many elephants are there now?

TPs- Do we add or subtract to solve the problem?

04.02.26

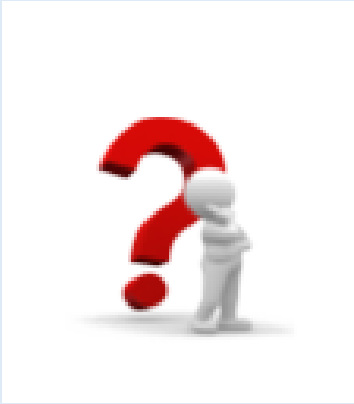

LQ: Can I measure using a standard unit?

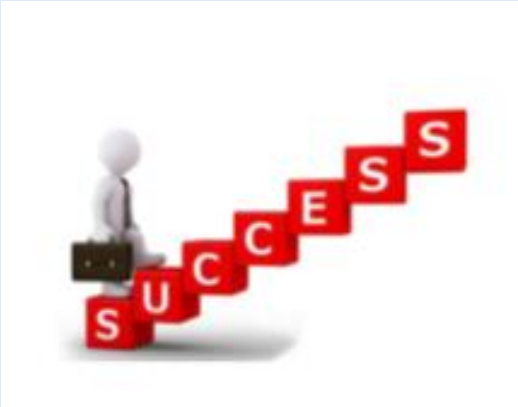

Steps to success

- I can understand height.
- I can compare height.
- I can use comparative language to describe different heights of objects.

Star words

measurement

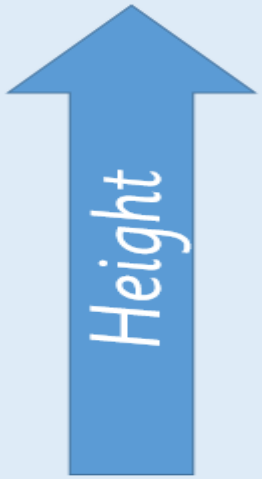

compare

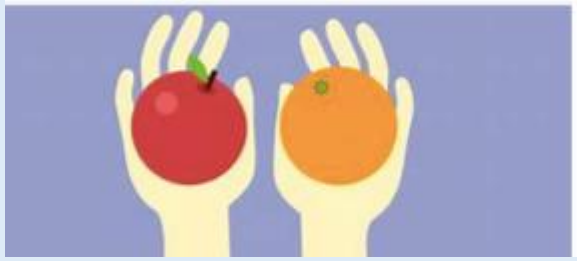

comparatives

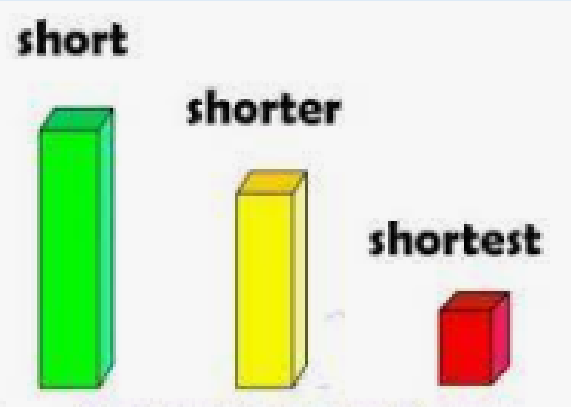

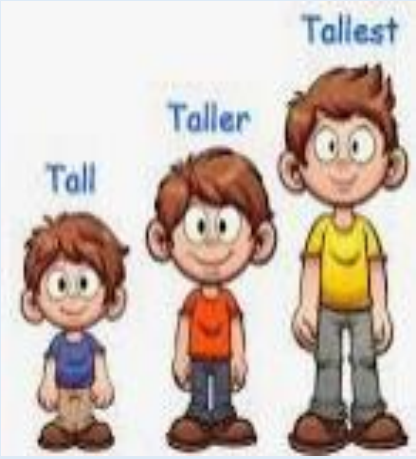

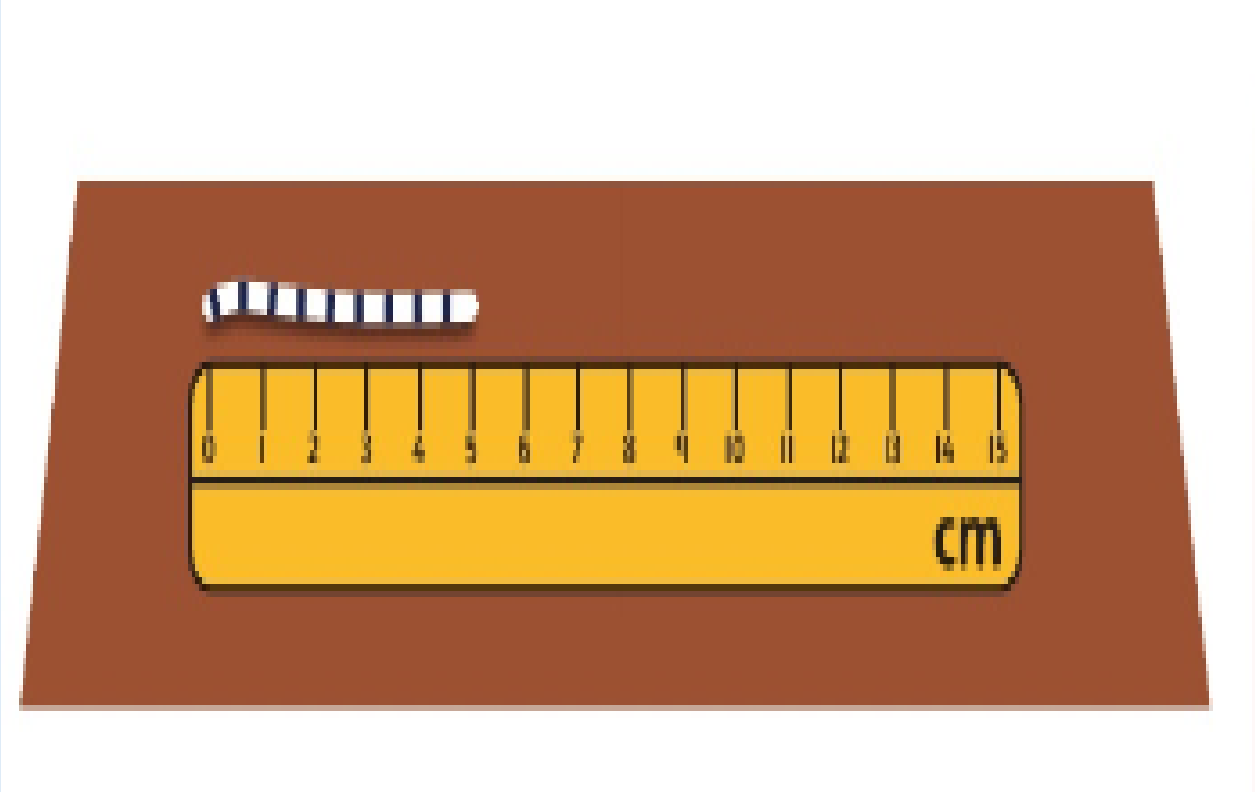

TPs- How long is the string?

TPs- How do you know?

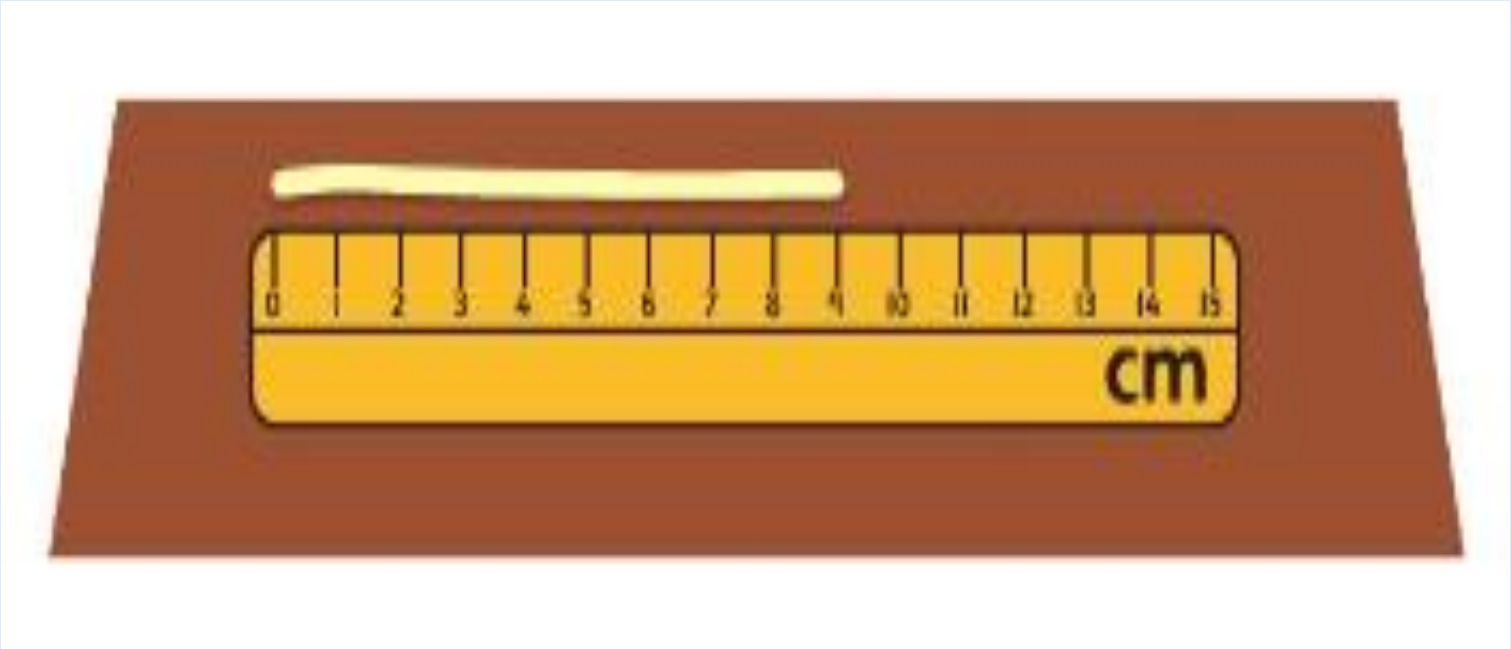

TPs- How long is the string?

TPs- How do you know ?

LQ: Can I measure using standard units?

04.02.26

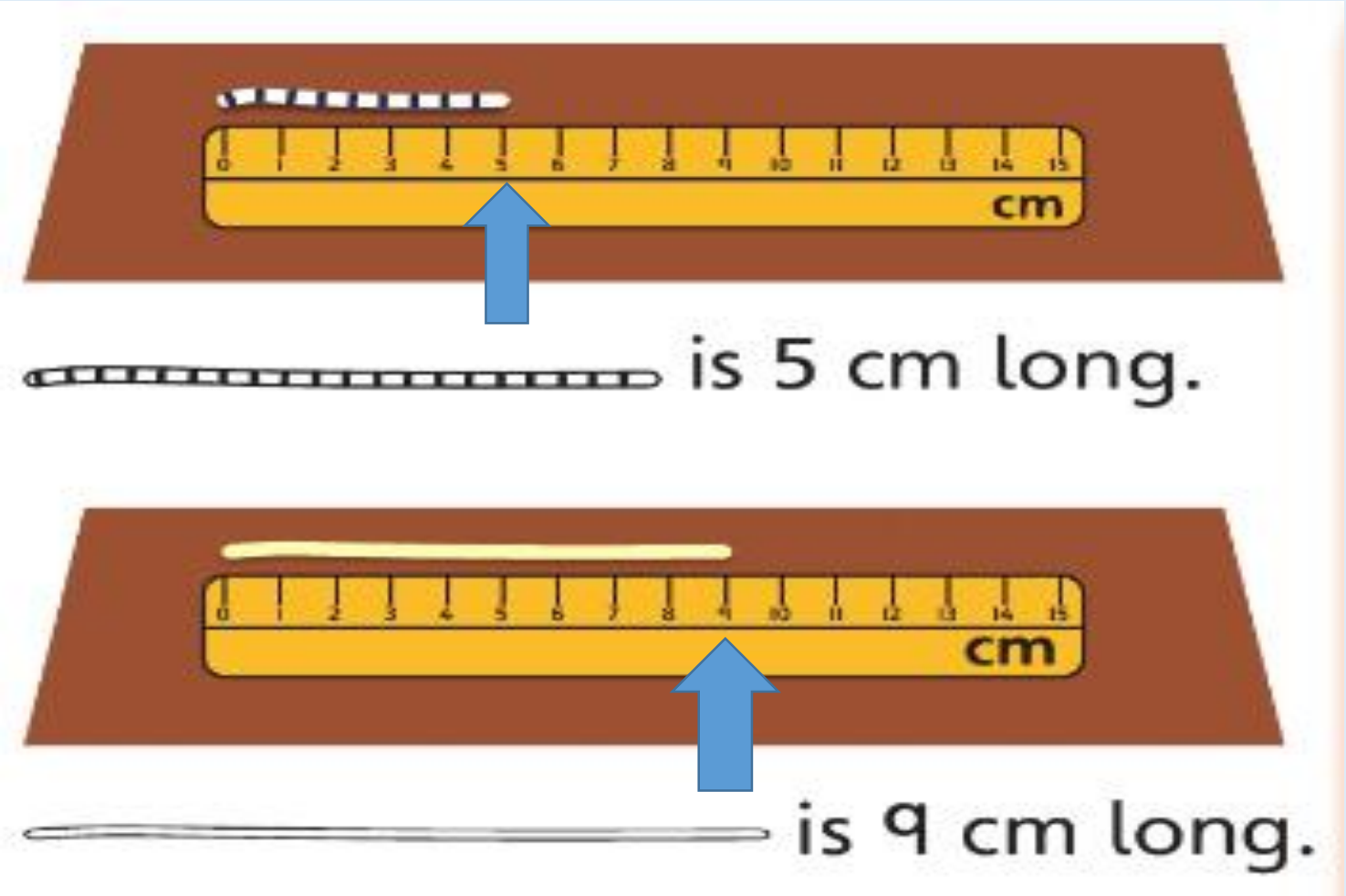

04.02.26

LQ: Can I measure using a standard unit?

1

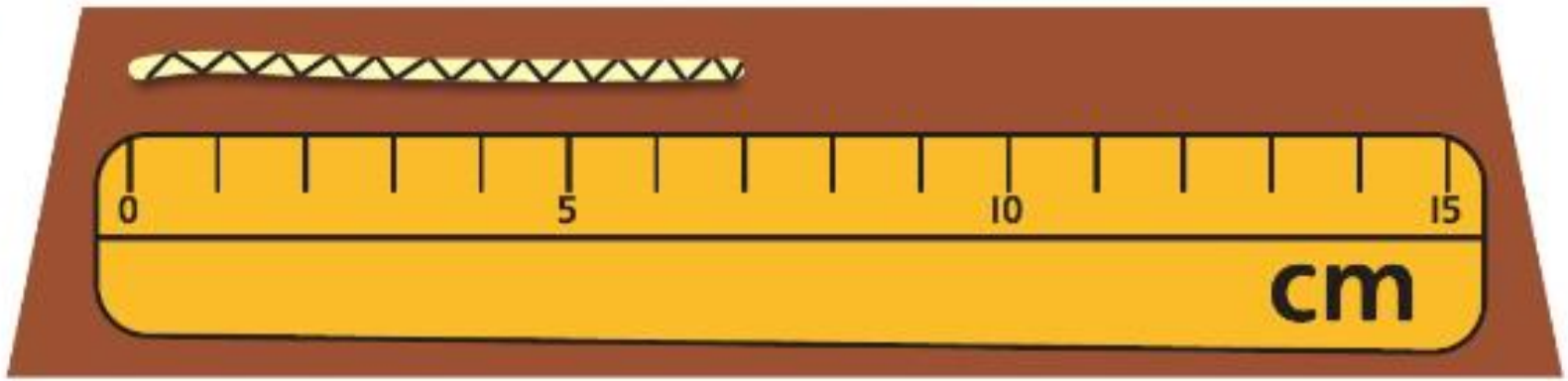

How long is the string?

The string is ☐ cm.

LQ: Can I measure using a standard unit?

04.02.26

2

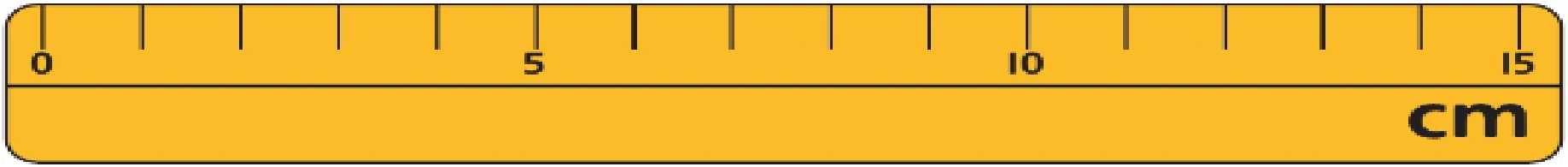

Use this ruler to measure a small pencil.

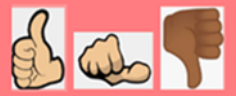

Self assessment

Do you understand how to measure using the standard unit CM?

LQ: Can I measure using a standard unit?

04.02.26

Task

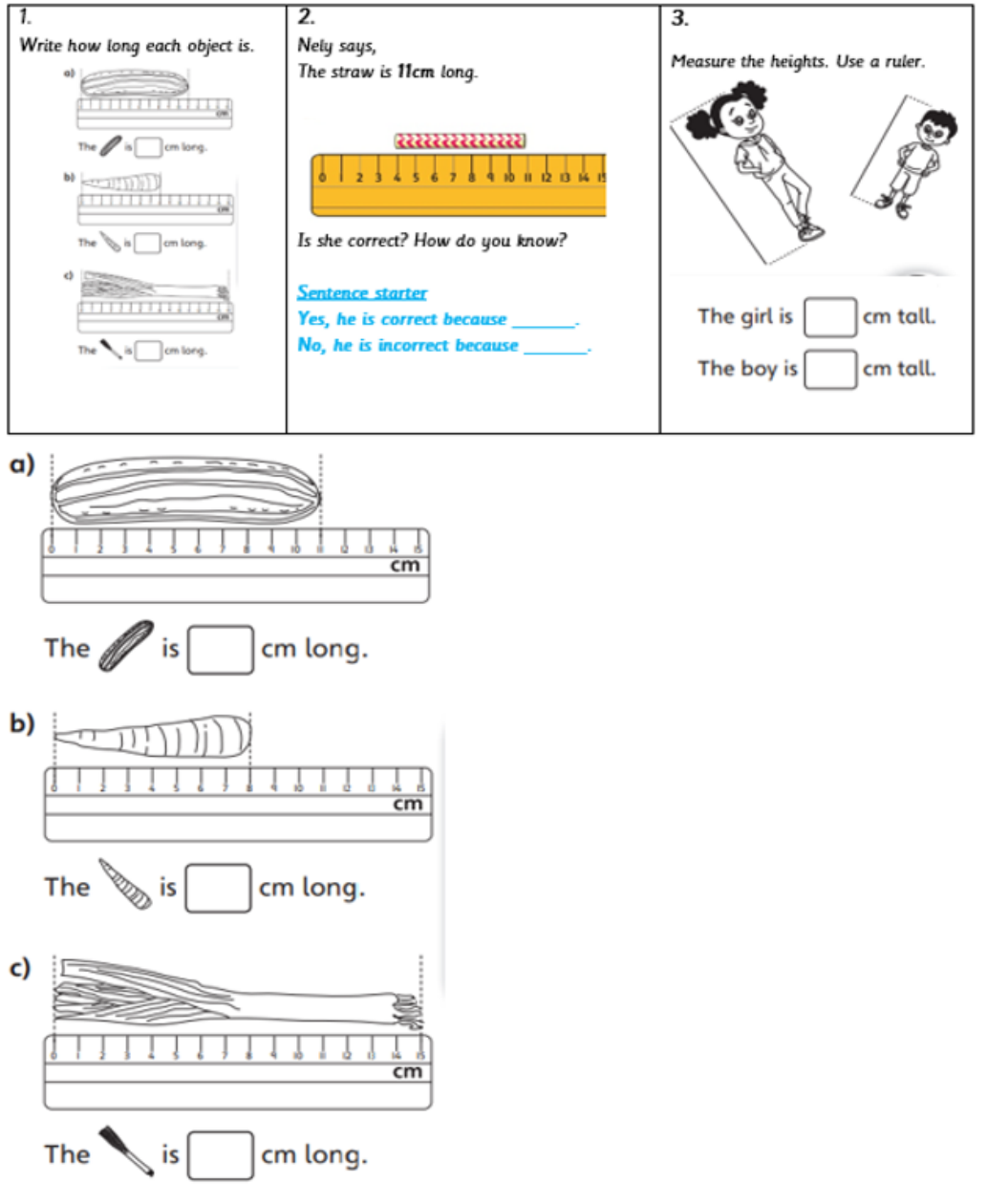

1.

Write how long each object is.

a) The ___ is ☐ cm long.

b) The ___ is ☐ cm long.

c) The ___ is ☐ cm long.

2.

Nely says,
The straw is **11cm** long.

Is she correct? How do you know?

Sentence starter

Yes, he is correct because _____.

No, he is incorrect because _____.

3.

Measure the heights. Use a ruler.

The girl is ☐ cm tall.

The boy is ☐ cm tall.

a) The ___ is ☐ cm long.

b) The ___ is ☐ cm long.

c) The ___ is ☐ cm long.

Working with an adult we measured objects using standard units and recorded our findings using a table. Then we recalled our findings. "The_____ is ____ cm tall/ long."

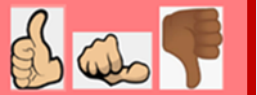

Self assessment

Do you understand the tasks?

Thursday 5th February 2026

L.Q. Can I solve a worded maths problem?

05.02.26

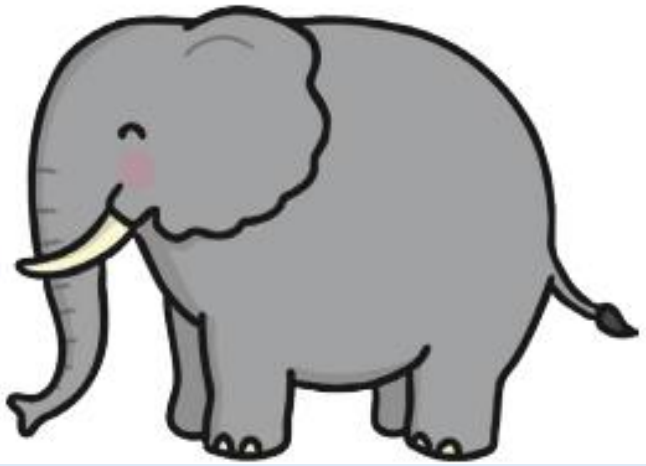

A herd of 11 elephants joins up with another herd of 5.

How many elephants are there now?

TPs- Do we add or subtract to solve the problem?

05.02.26

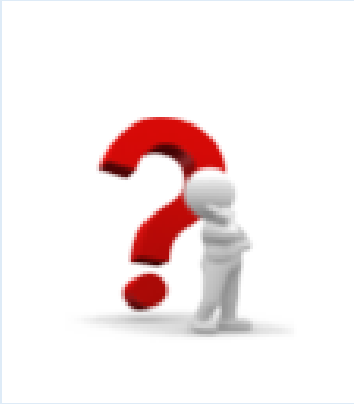

LQ: Can I solve problems related to measure?

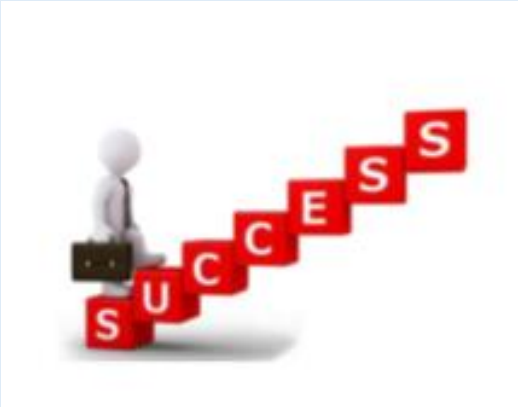

Steps to success

- I can understand height.
- I can compare height.
- I can use comparative language to describe different heights of objects.

Star words

measurement

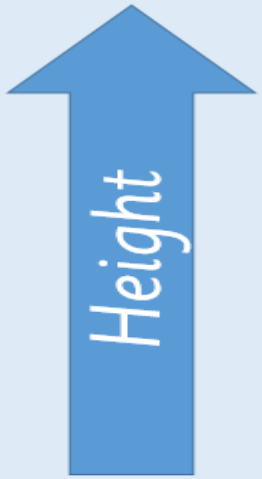

compare

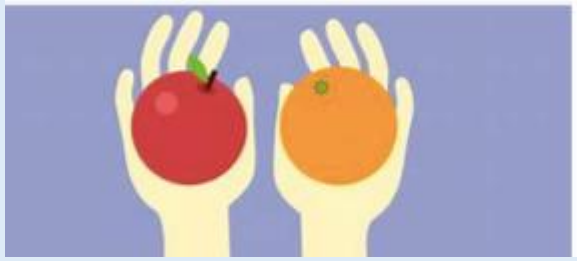

comparatives

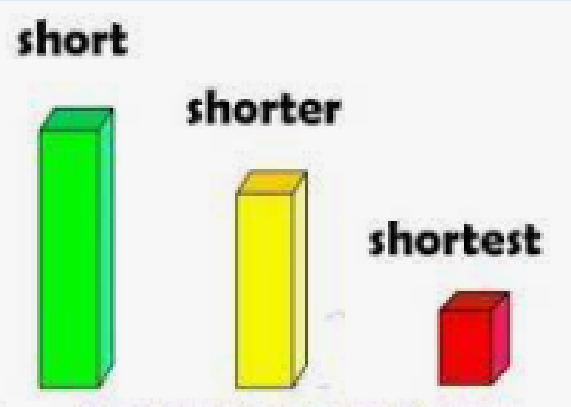

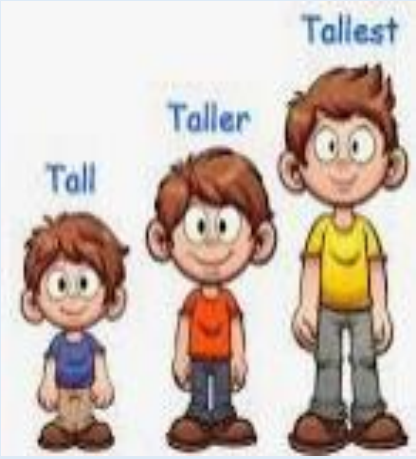

LQ: Can I solve problems related to measure?

05.02.26

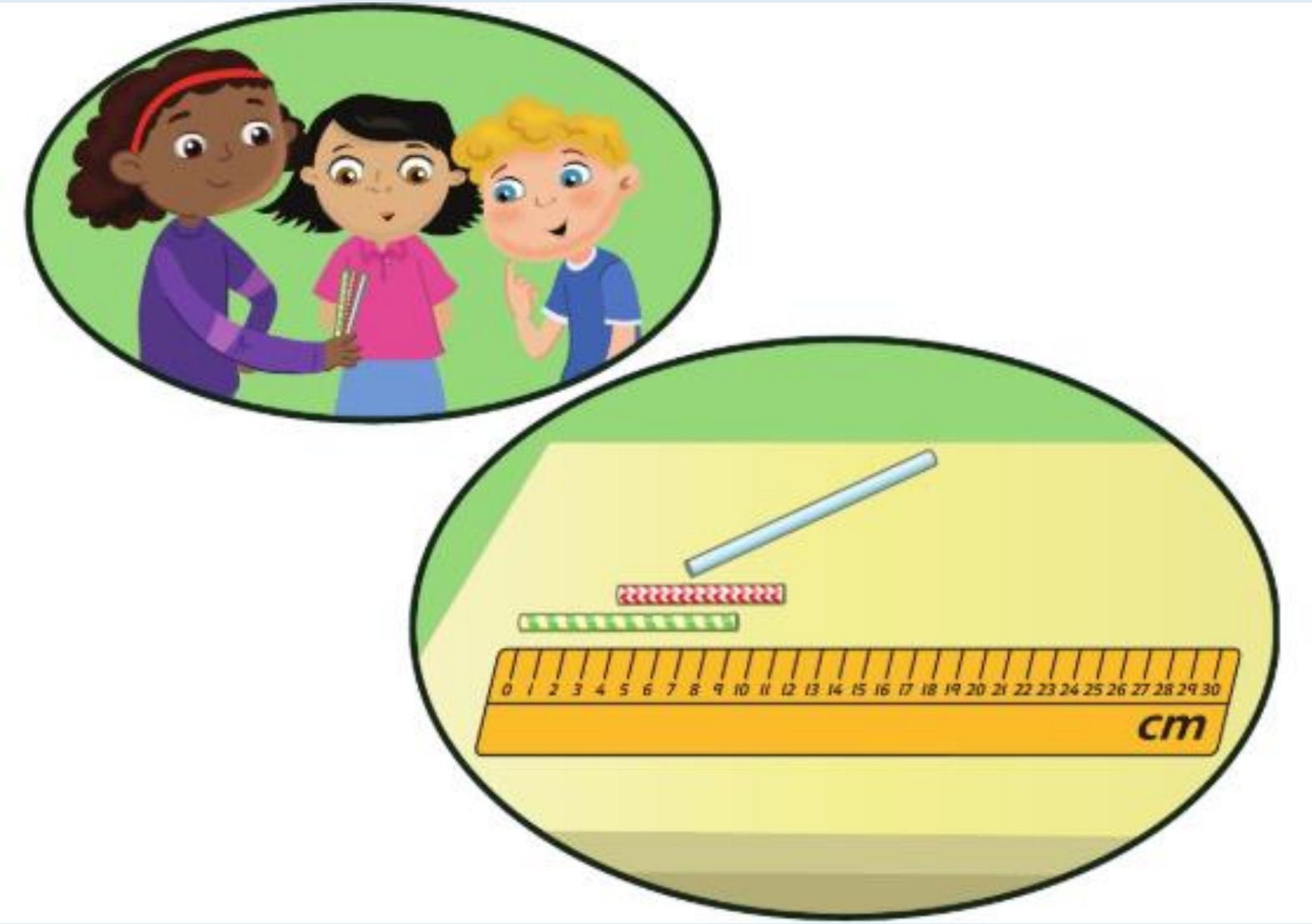

TPs- What is the length of the green stripy straw?

LQ: Can I solve problems related to measure?

05.02.26

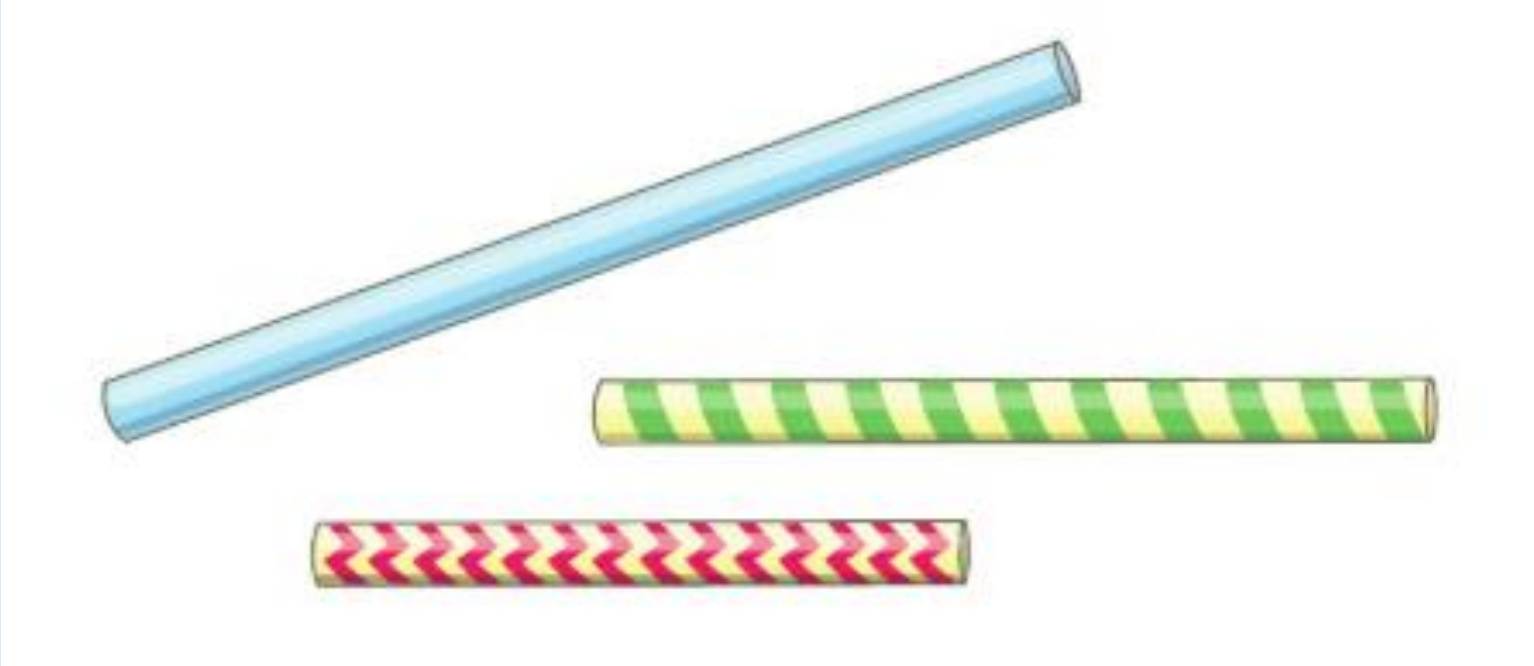

TPs- How can we order the lengths of these straw?

Kofi puts the green stripy straw and the red zig-zag straw next to each other in a line.

TPs- What is the total length?

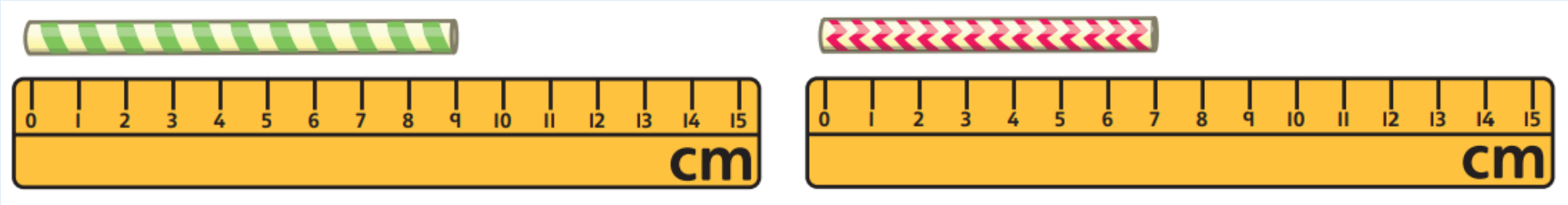

We need to work out the length of each straw and then add the two numbers together.

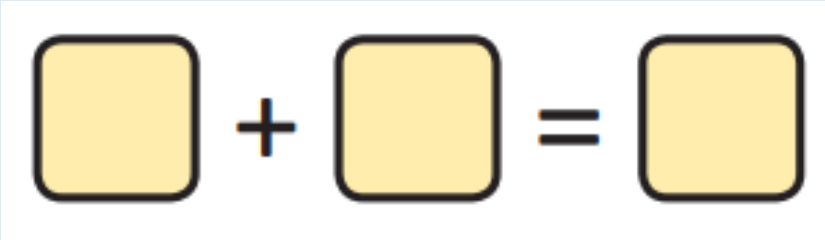

The length of the green straw is _____.

The length of the red straw is _____.

The total length is _____ cm.

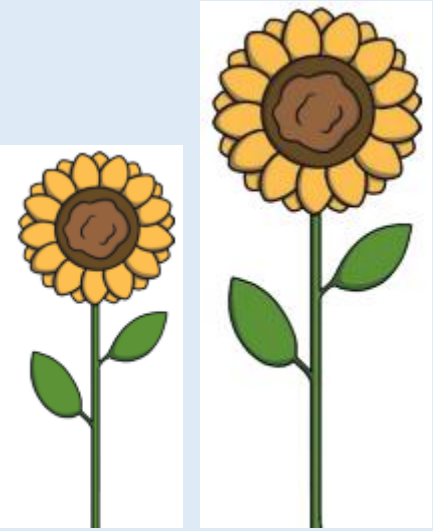

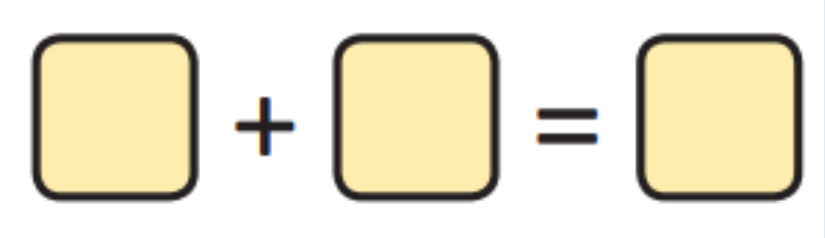

First, the flower was 12cm tall.

Then, it grew by 15cm.

TPs- How tall is the flower now?

The total height is _____ cm.

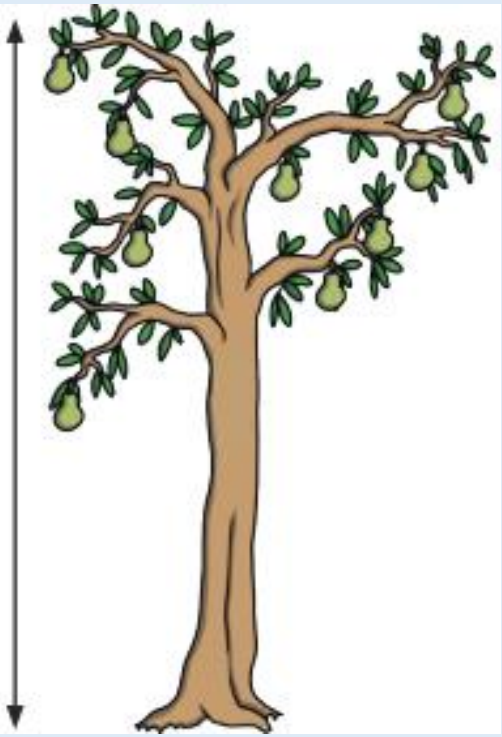

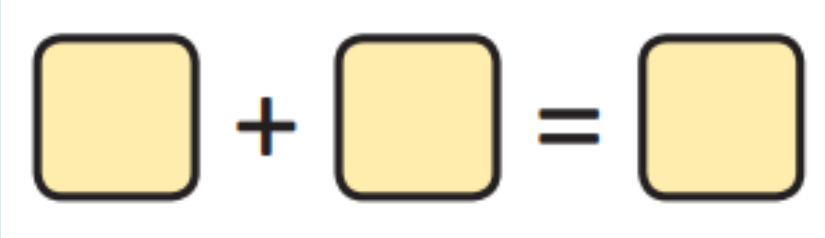

The apple tree is double the height of the pear tree.

4 cm

TPs- How tall is the apple tree?

The total height is _____ cm.

Adding Lengths

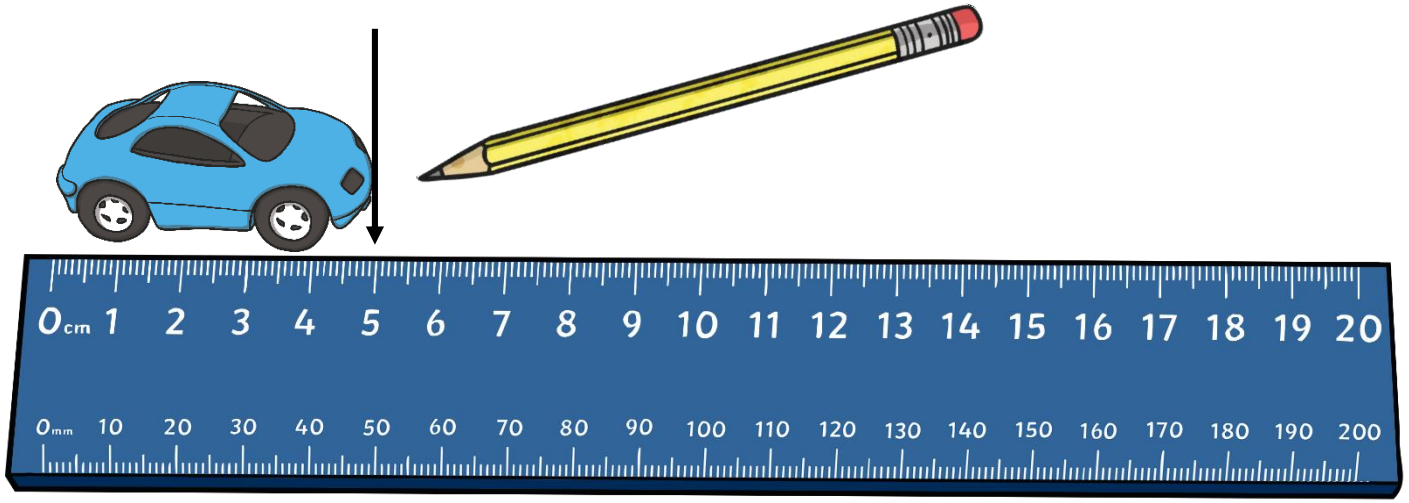

How long is the toy car?

The car is 5cm long.

LQ: Can I solve problems related to measure?

05.02.26

Adding Lengths

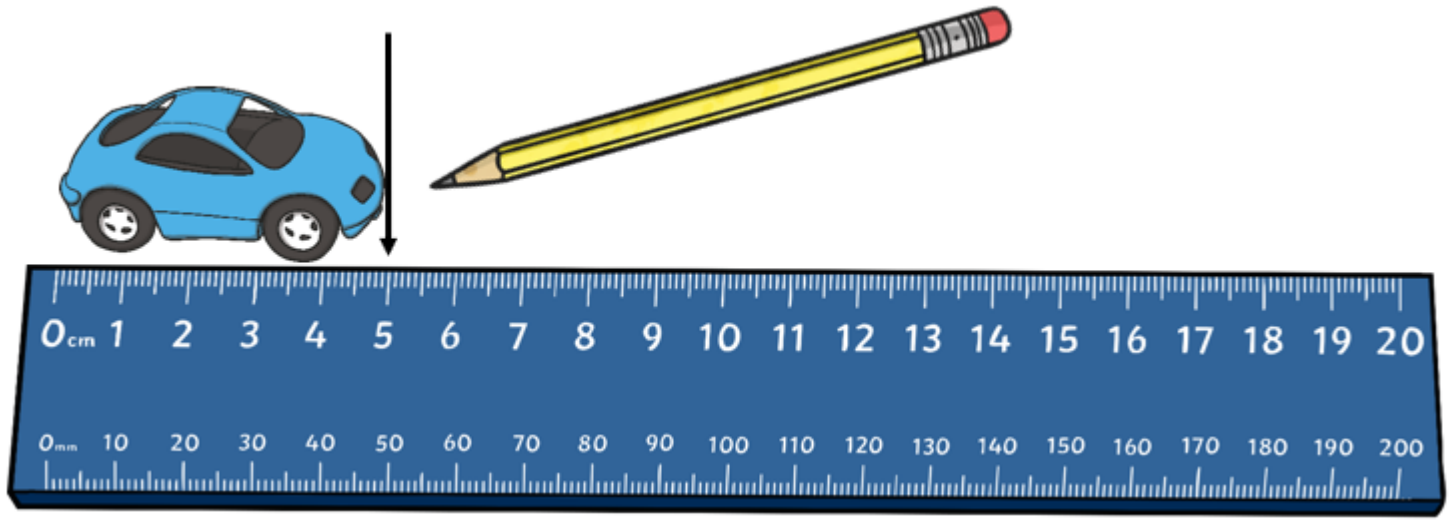

How long are 2 cars?

Each car is 5cm long. Therefore 5cm + 5cm = ____?

Together, they are 10cm long.

LQ: Can I solve problems related to measure?

05.02.26

Adding Lengths

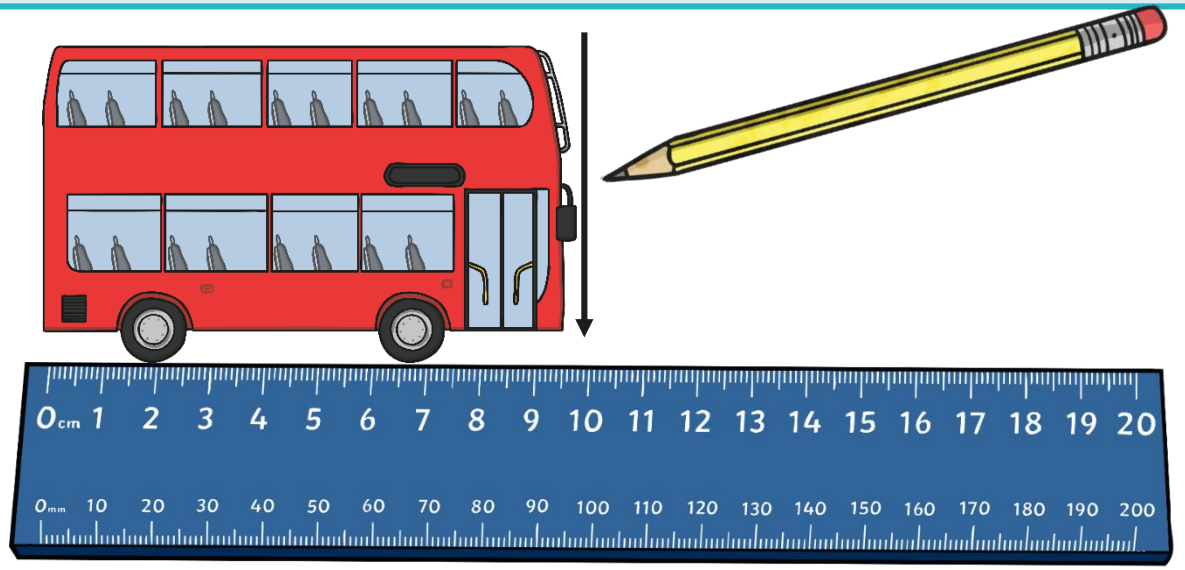

How long is the bus?

The bus is 10cm long.

LQ: Can I solve problems related to measure?

05.02.26

Adding Lengths

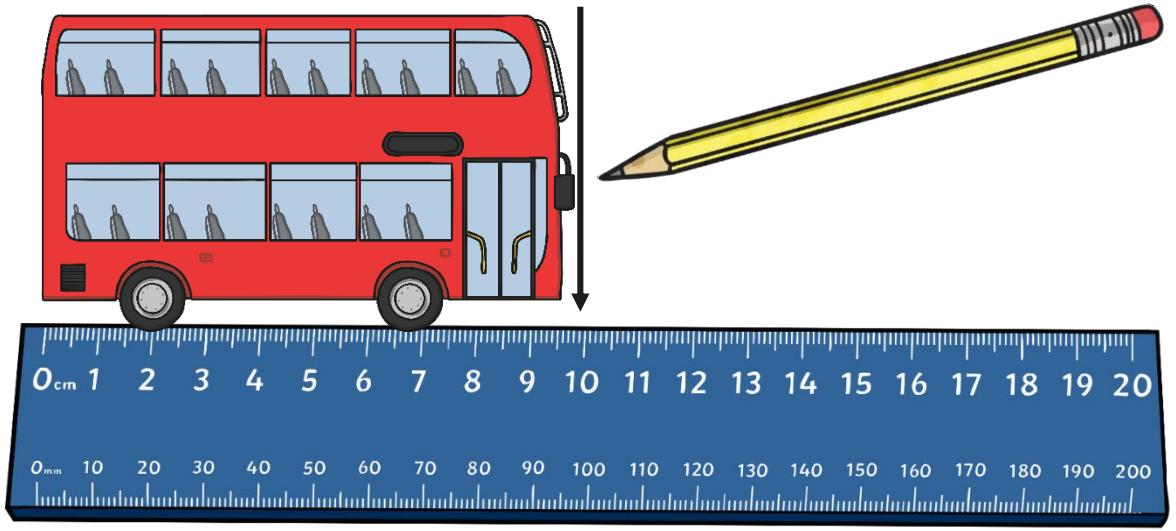

How long are two buses?

Each bus is 10cm long. Therefore we need add 10cm + 10cm =____?

Together, they are 20cm long.

LQ: Can I solve problems related to measure?

05.02.26

Adding Lengths

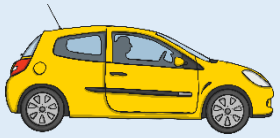

5cm

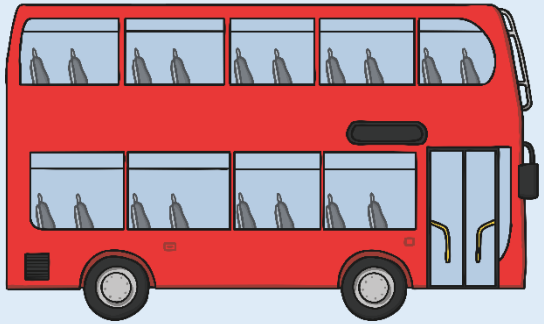

10cm

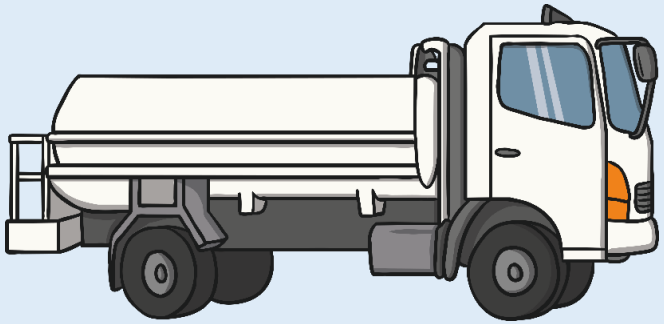

14cm

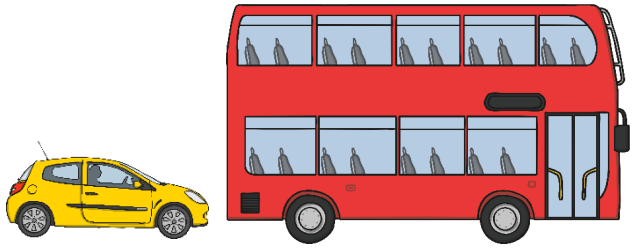

What is the total length of these 2 vehicles?

_____cm + _____cm = _____cm

LQ: Can I solve problems related to measure?

05.02.26

Adding Lengths

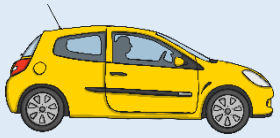

5cm

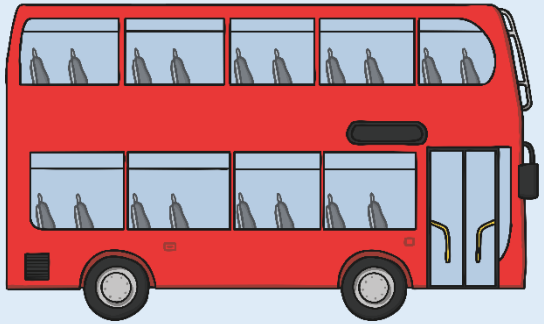

10cm

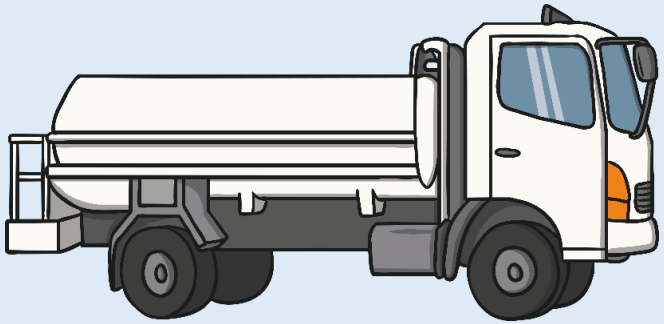

14cm

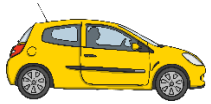

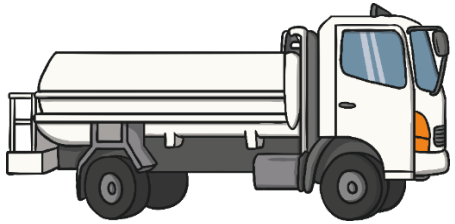

What is the total length of these 2 vehicles?

____cm + _____cm = _____cm

Self assessment

Do you understand the tasks?

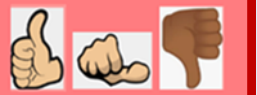

LQ: Can I solve problems related to measure?

05.02.26

Task

Toy	Length
car 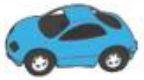	6cm
bus 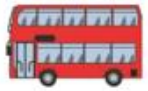	9cm
truck 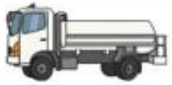	13cm
train 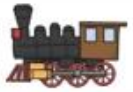	10cm

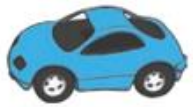

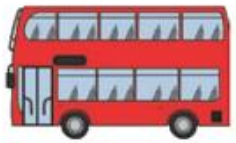

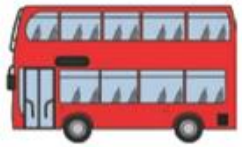

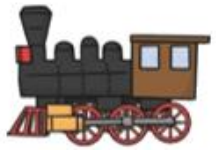

What is the total length?

____cm + ____cm = ____cm

____cm + ____cm = ____cm

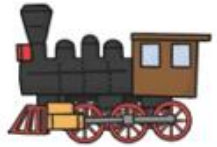 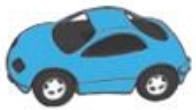 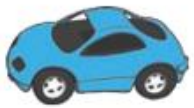 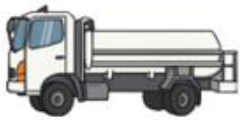

____cm + ____cm = ____cm

____cm + ____cm = ____cm

Use the information on the table to help you complete the statements.

Note: Provide resources for children to use to support addition.

Self assessment

Do you understand the tasks?

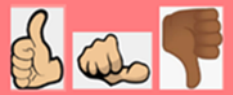

Friday 6th February 2026

L.Q. Can I measure length using a ruler?

06.02.26

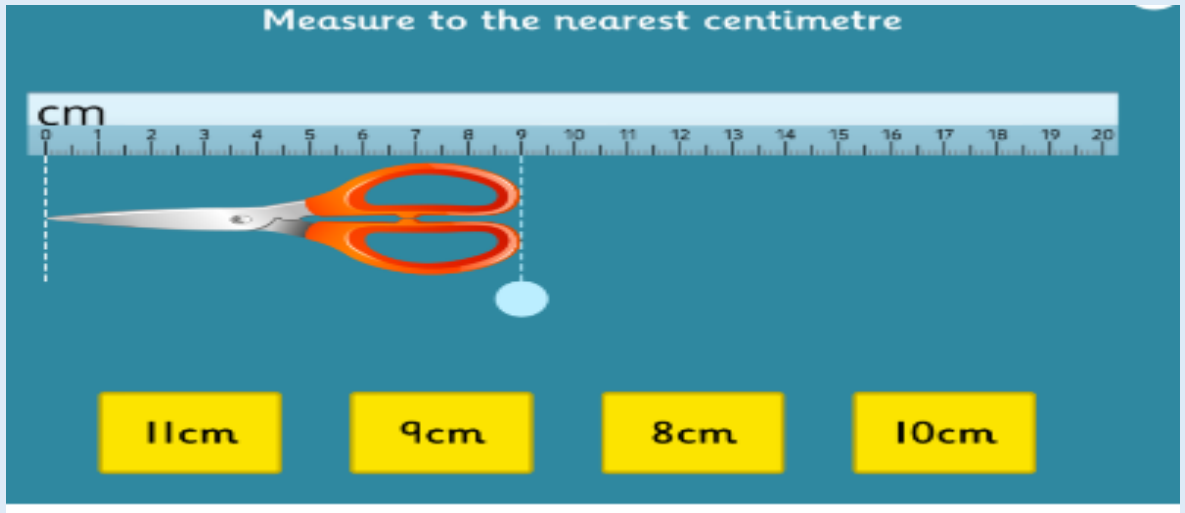

Let's recap our previous learning. Can we measure objects in centimetres?

https://www.topmarks.co.uk/maths-games/measuring-in-cm

06.02.26

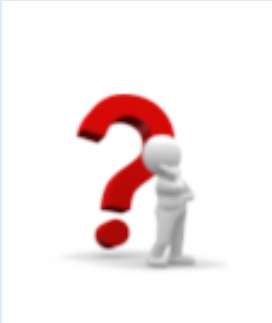

L.Q: Can I compare the weight of objects?

Steps to success

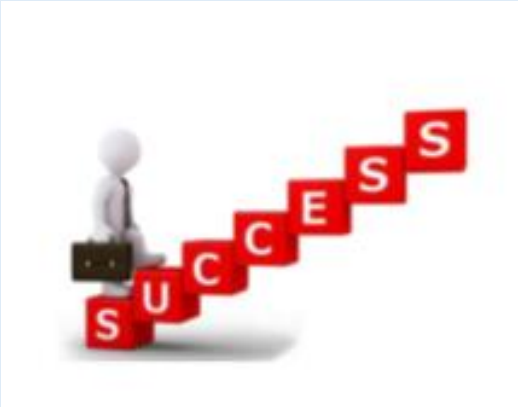

- I understand what weight is.
- I can use a scale to measure weight.
- I can compare the weight of objects using comparative language.

Star words

scale

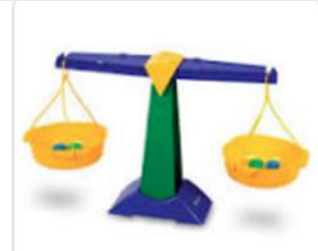

compare

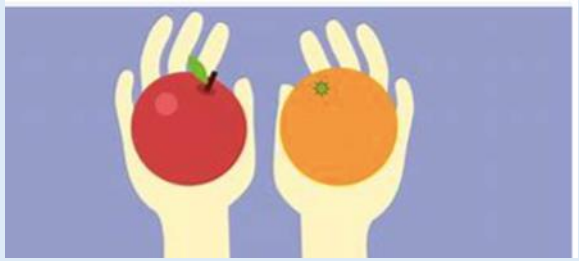

weight

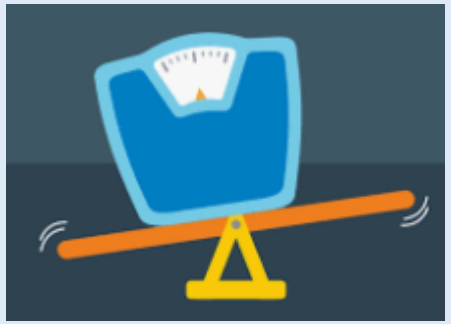

heavy/ heavier

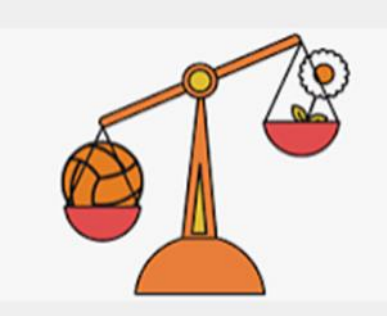

light/ lighter

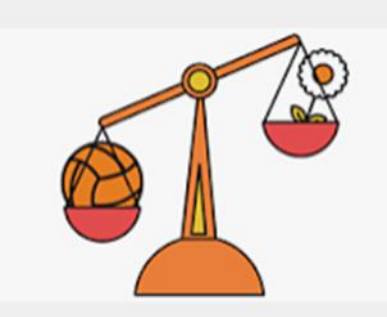

balanced/equal

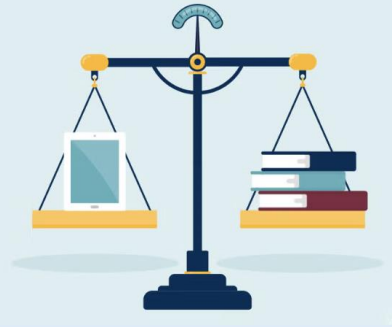

Today and next week we are going to measure weight of objects in the classroom and compare them.

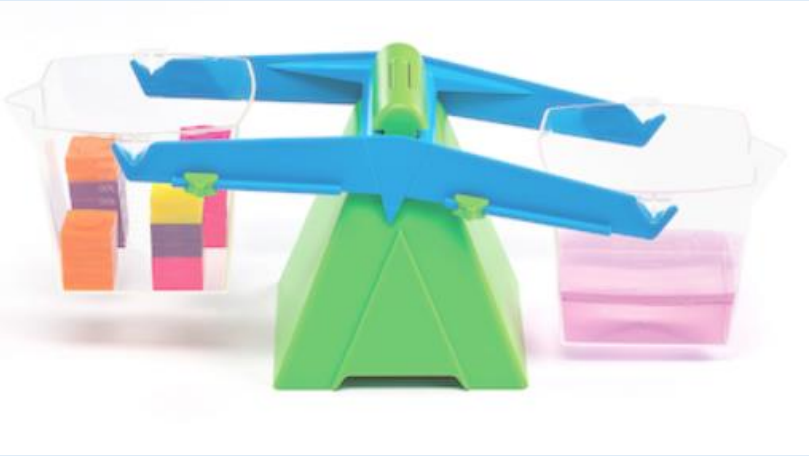

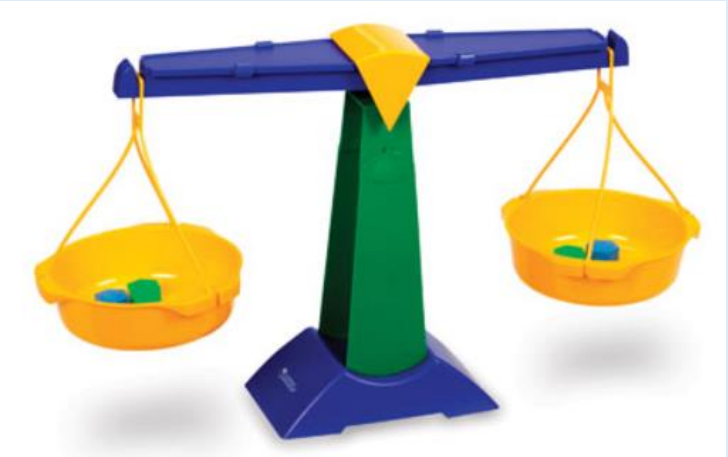

We measure weight to check how heavy or light something is. When we compare weight, we use balance scales.

L.Q: Can I compare the weight of objects?

10.02.26

https://pbskids.org/peg/games/happy-camel/

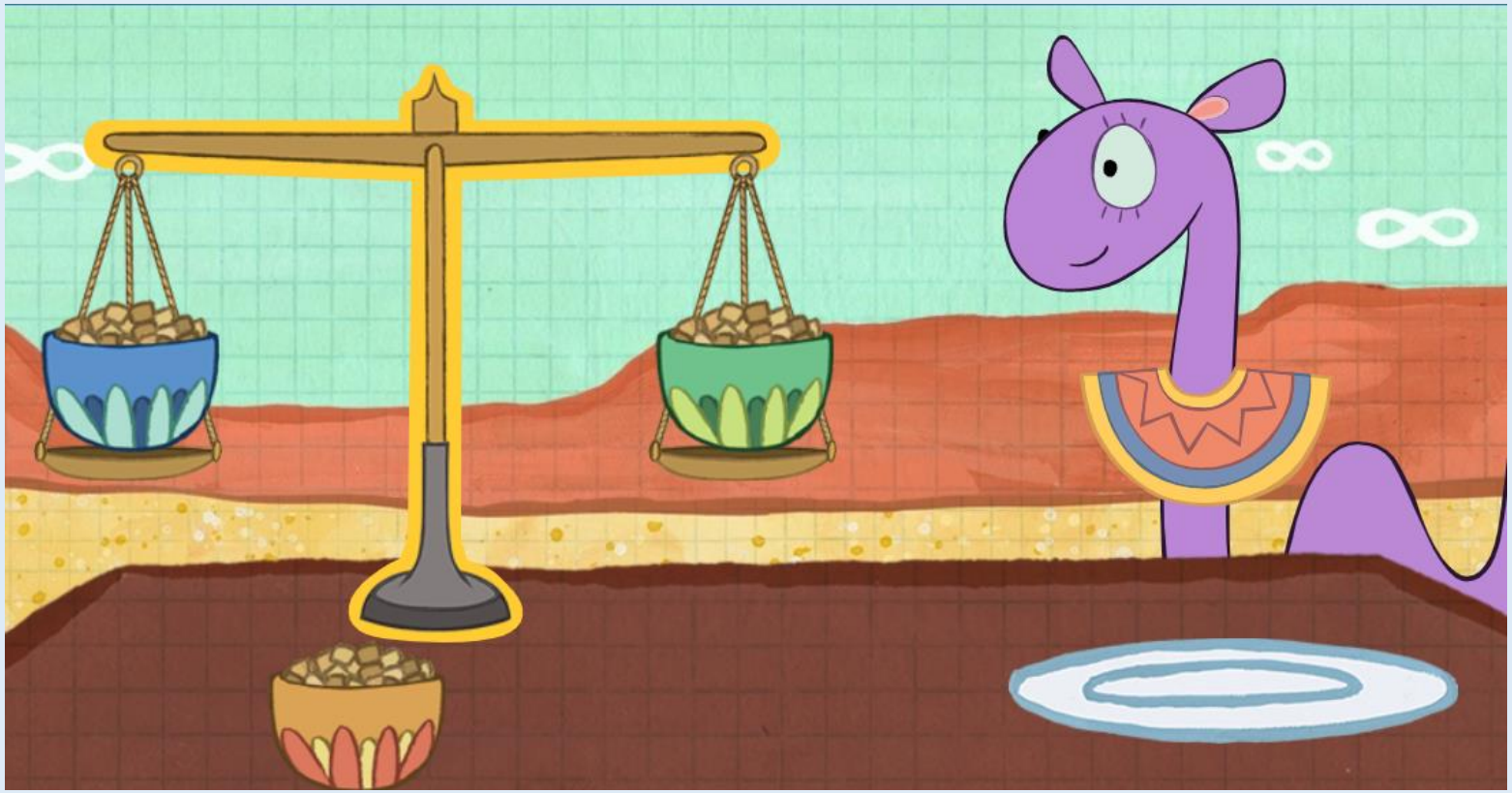

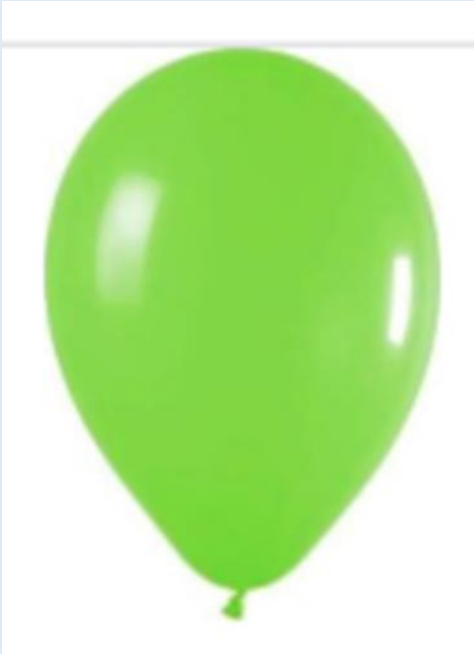

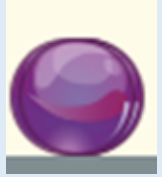

TPs- Which item will be **heavier**? The green balloon or the purple marble?

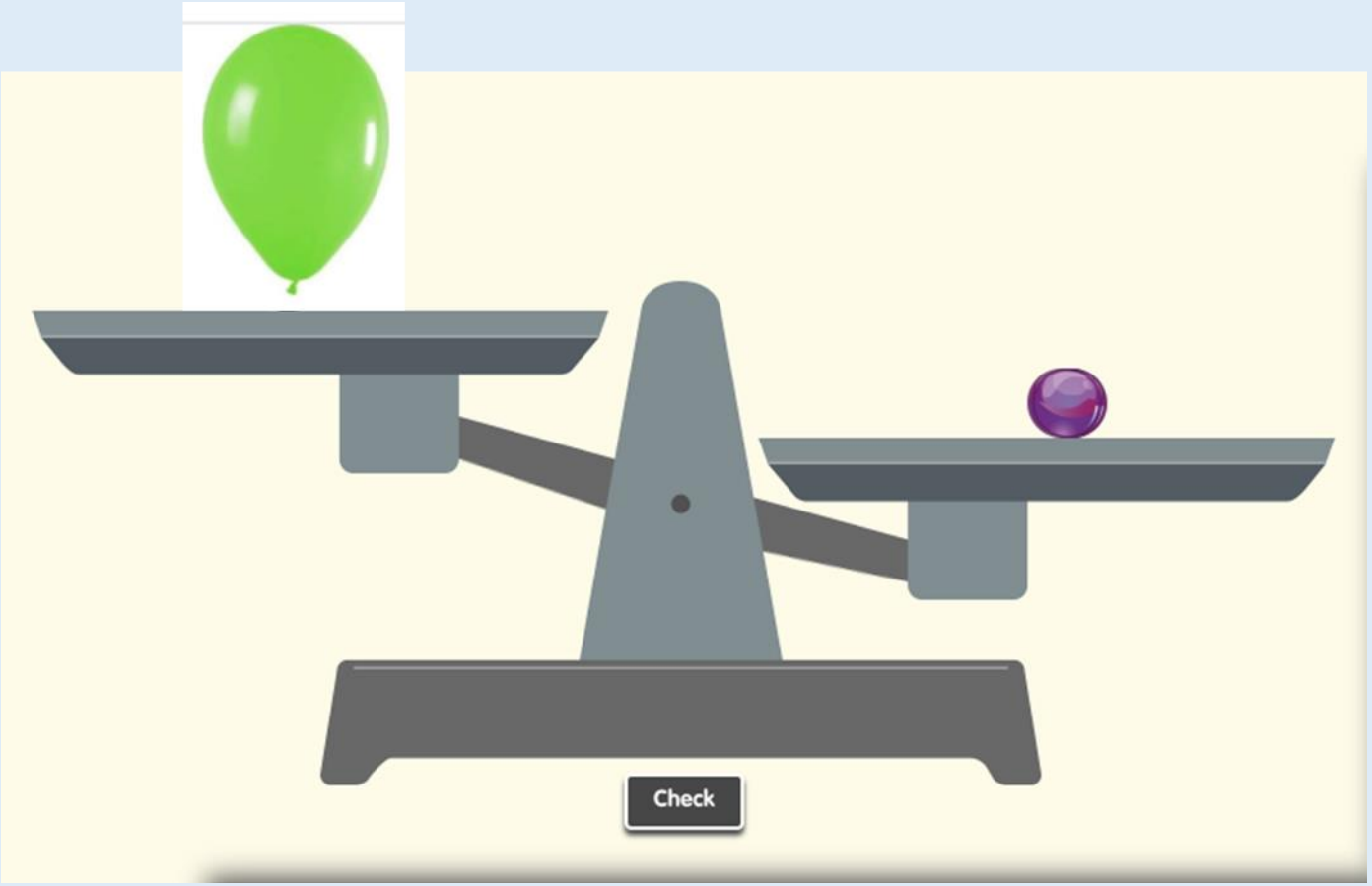

TPs- How can we find out?

Even though the balloon is bigger than the marble, it is lighter than the small marble. The size of an object does not always determine the **weight** of an object.

When an object is heavier the scale will move down.

L.Q. Can I compare the weight of objects?

10.02.26

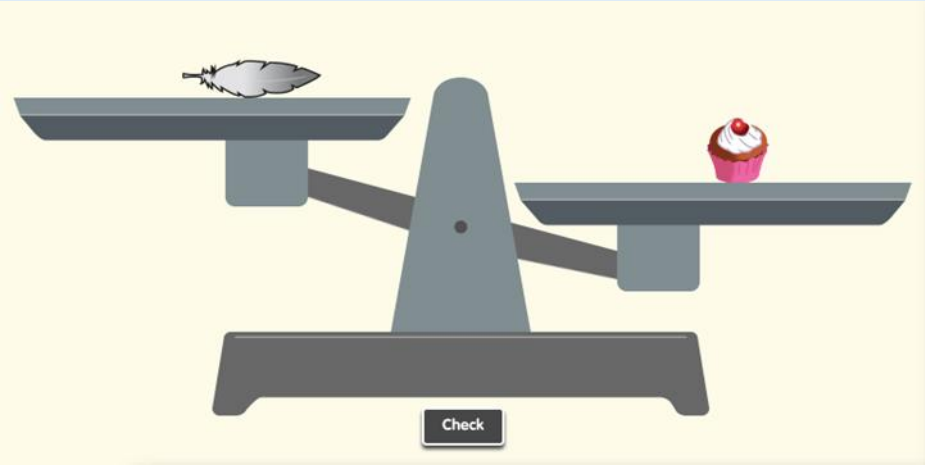

The feather is lighter than the cupcake.

The cupcake is heavier than the feather.

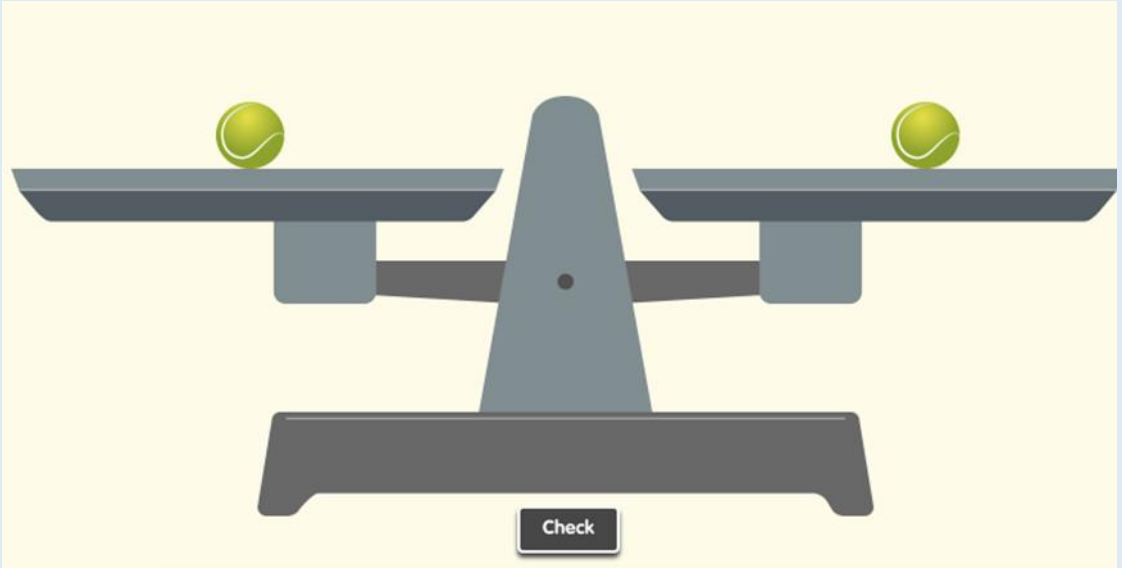

TPs- How would you compare the weight of the tennis balls?

Remember when an object is heavier the scale will move down.

Self assessment

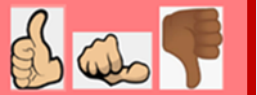

Do you understand how to compare weight?

Your task

Practical activity!

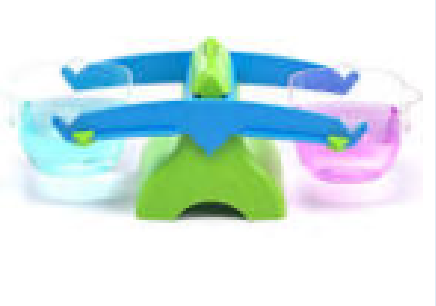

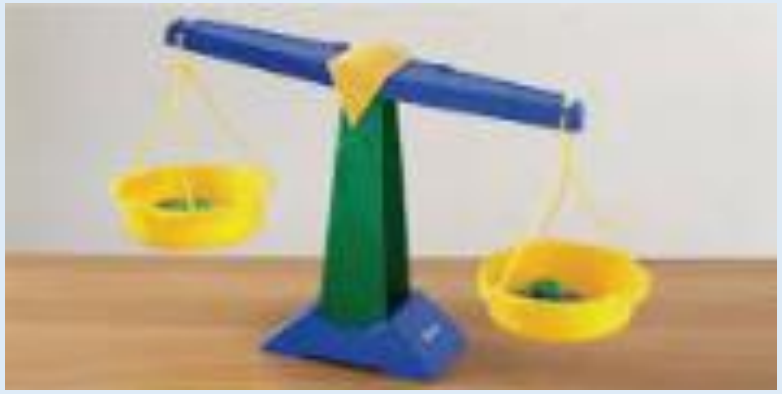

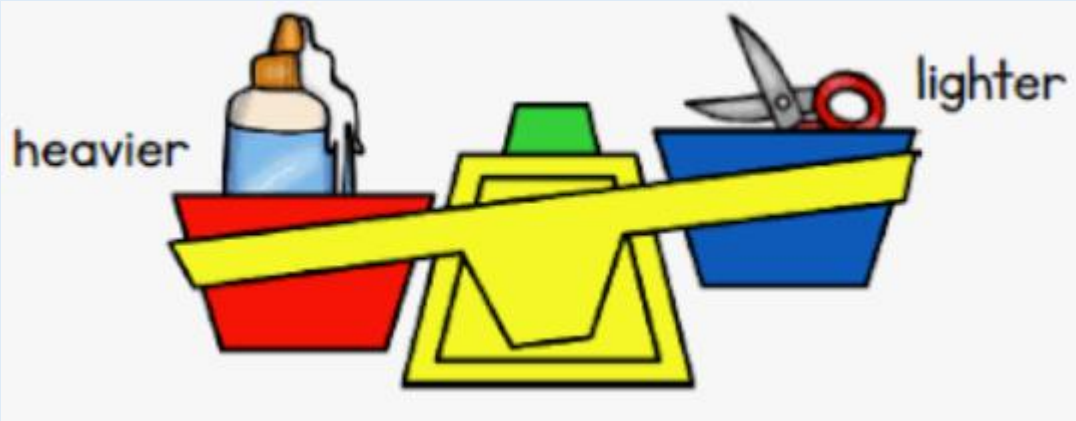

Work in groups to **measure** and **compare** the **weight** of objects in the classroom, using **scales**.

Self assessment

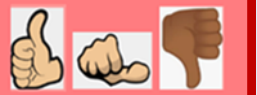

Do you understand the task?